LENDI INSTITUTE OF ENGINEERING AND TECHNOLOGY

(Approved by A.I.C.T.E & Affiliated to JNTU, Kakinada)
Jonnada (Village), Denkada (Mandal), Vizianagaram Dist – 535005
Phone No. 08922-241111, 241112
E-Mail: lendi_2008@yahoo.com **Website: www.lendi.org**

DEPARTMENT OF ELECTRONICS AND COMMUNICATION ENGINEERING

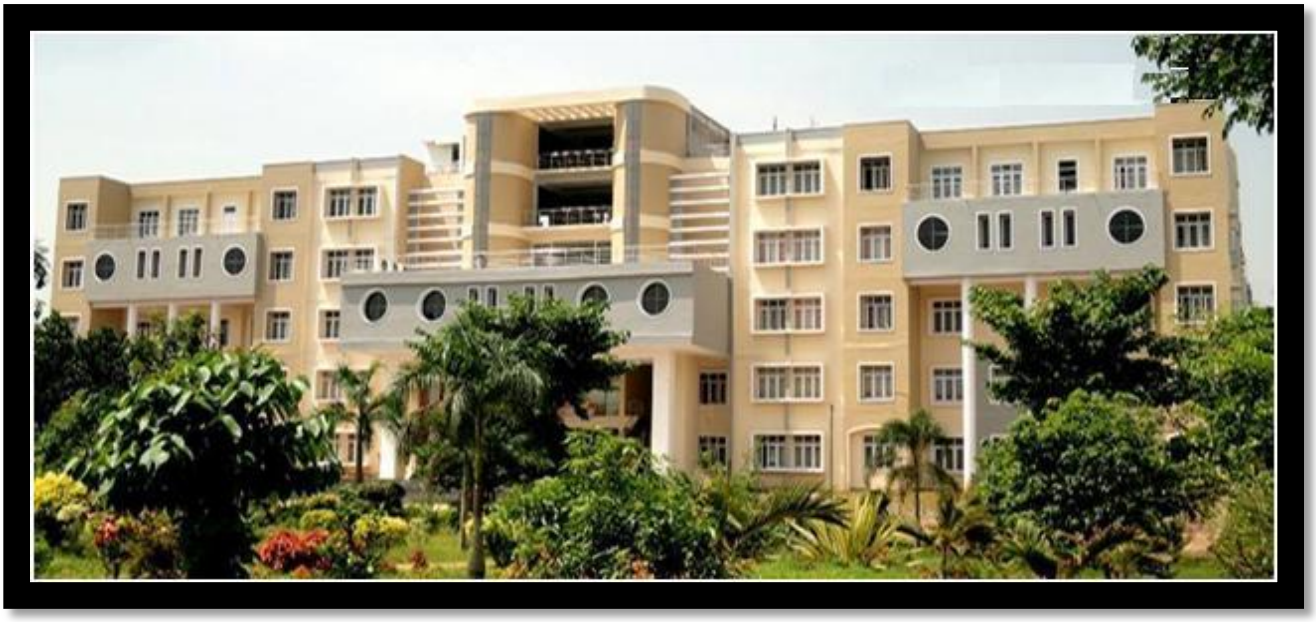

LINEAR INTEGRATED CIRCUITS APPLICATIONS LABORATORY OBSERVATION

Name:

Regd No: **Year&Sem:**

Academic Year:

List of Experiments

Minimum Twelve Experiments to be conducted:

1. Study of OP AMPs – IC 741, IC 555, IC 565, IC 566, IC 1496 – functioning, parameters and Specifications.
2. OP AMP Applications – Adder, Subtractor, Comparator Circuits.
3. Integrator and Differentiator Circuits using IC 741.
4. Active Filter Applications – LPF, HPF (first order)
5. Active Filter Applications – BPF, Band Reject (Wideband) and Notch Filters.
6. IC 741 Oscillator Circuits – Phase Shift and Wien Bridge Oscillators.
7. Function Generator using OP AMPs.
8. IC 555 Timer – Monostable Operation Circuit.
9. IC 555 Timer – Astable Operation Circuit.
10. Schmitt Trigger Circuits – using IC 741 and IC 555.
11. IC 565 – PLL Applications.
12. IC 566 – VCO Applications.
13. Voltage Regulator using IC 723.
14. Three Terminal Voltage Regulators – 7805, 7809, 7912.
15. 4 bit DAC using OP AMP.

EXPERIMENT NO: 1 **Date:**

STUDY OF OP-AMPS

AIM: To study the pin configurations, specifications & functioning of different integrated circuits used in the practical applications.

APPARATUS REQUIRED:
a) IC µA 741 OP-Am
b) NE ISE 555/SE 555C
c) VCO IC 566
d) Phase Locked Loop NE/SE 565
e) IC 723 Voltage Regulator
f) Three Terminal Voltage Regulators

a) µA 741 OP-AMP

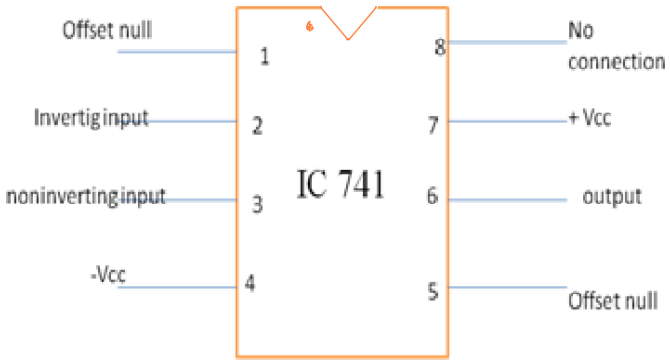

Fig 1.1 Pin diagram for IC 741

Pin configuration

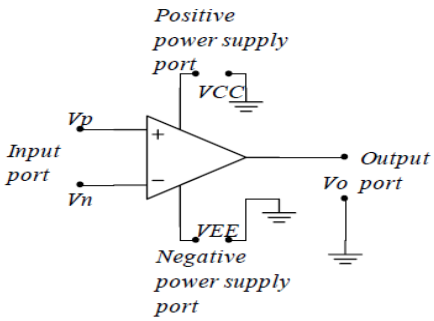

Fig 1.2 Symbol for IC 741

The operational amplifier (op-amp) is a voltage controlled voltage source with very high gain. It is a five terminal four port active element. The symbol of the op-amp with the associated terminals and ports is shown in Figures.

The power supply voltages *VCC* and *VEE* power the operational amplifier and in general define the output voltage range of the amplifier. The terminals labeled with the "+" and the "-" signs are called non-inverting and inverting respectively. The input voltage Vp and Vn and the output voltage Vo are referenced to ground.

Specifications

1.Supply voltage:

µA 741A, µA741, µA741E	±22v
µA 741C	±18v

2.Internal power dissipation

Dip package	310mw
Differential input voltage	±30v

3.Operating temperature range

Military(µA 741A, µA741)	-55^0 to $+125^0$ C.
4.Commercial (µA 741E, µA 741C)	0^0 C to $+70^0$ C.
5.Input offset voltage	1.0 mV.
6.Input Bias current	80 nA.
7.PSRR	30µV/V.
8.Input resistance	2MΩ.
9.CMRR	90dB.
10. Output resistance	75Ω.
11. Bandwidth	1.0 MHz.
12. Slew rate	0.5 V/µ sec.

Applications of IC 741: Adder, substractor, comparator, filters, oscillators

b) NE / SE 555 TIMER

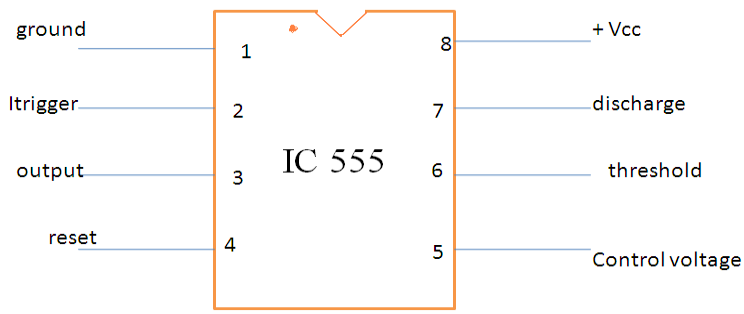

Fig 1.3 Pin diagram for IC 555

Pin configuration

One of the most versatile linear ICs is the 555 timer which was first introduced in early 1970 by Signetic Corporation giving the name as SE/NE 555 timer. This IC is a monolithic timing circuit that can produce accurate and highly stable time delays or oscillation. Like other commonly used op-amps, this IC is also very much reliable, easy to use and cheaper in cost. It has a variety of applications including monostable and astable multivibrators, dc-dc converters, digital logic probes, waveform generators, analog frequency meters and tachometers, temperature measurement and control devices, voltage regulators etc. The timer basically operates in one of the two modes either as a monostable (one-shot) multivibrator or as an astable (free-running) multivibrator.The SE 555 is designed for the operating temperature range from – 55°C to 125° while the NE 555 operates over a temperature range of 0° to 70°C.

Specifications:

1. Supply voltage	4.5V to 18V
2. Supply current	3mA
3. Output voltage (low)	0.1V
4. Output voltage (high)	12.5V & 3.3V
5. Maximum operating frequency	500 kHz
6. Timing	µsec to hours

Applications of IC 555: Multivibrators, Oscillators, generation of PWM

c)

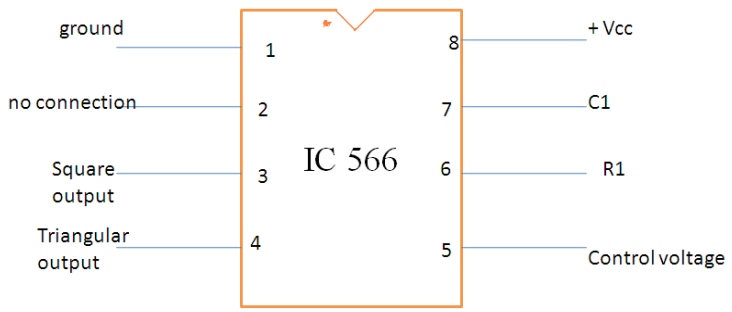

Fig 1.4 Pin diagram for IC 566

IC 566 pin configuration

The NE/SE566 Function Generator is a voltage-controlled oscillator of exceptional linearity with buffered square wave and triangle wave outputs. The frequency of oscillation is determined by an external resistor and capacitor and the voltage applied to the control terminal. The oscillator can be programmed over a ten-to-one frequency range by proper selection of an external resistance and modulated over a ten-to-one range by the control voltage, with exceptional linearity

Specifications:

1. Operating supply voltage	12V to 24V
2. Operating supply current	12.5mA
3. Input voltage	$3V_{p-p}$
4. Operating temperature	0 to 70°C
5. Power dissipation	30mw

Applications of VCO: Frequency modulation, Voltage to frequency converter

d) NE / SE 565 PHASE LOCKED LOOP

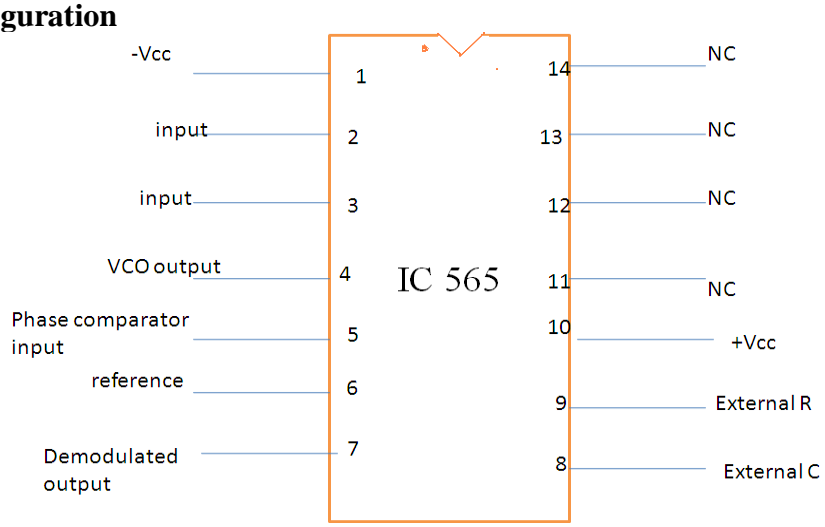

Fig 1.5 Pin diagram for IC 565

Specifications:

Pin configuration

1. Maximum supply voltage	26v
2. Input voltage	3v (p-p)
3. Power dissipation	300mw
4. Operating temperature range	NE565-0^0 to 700C, SE 565-55to 1250C
5. Supply voltage	12v
6. Supply current	8mA
7. Output current sink	1mA
8. Output current source	10mA

Applications of IC 565: FM demodulation

e)

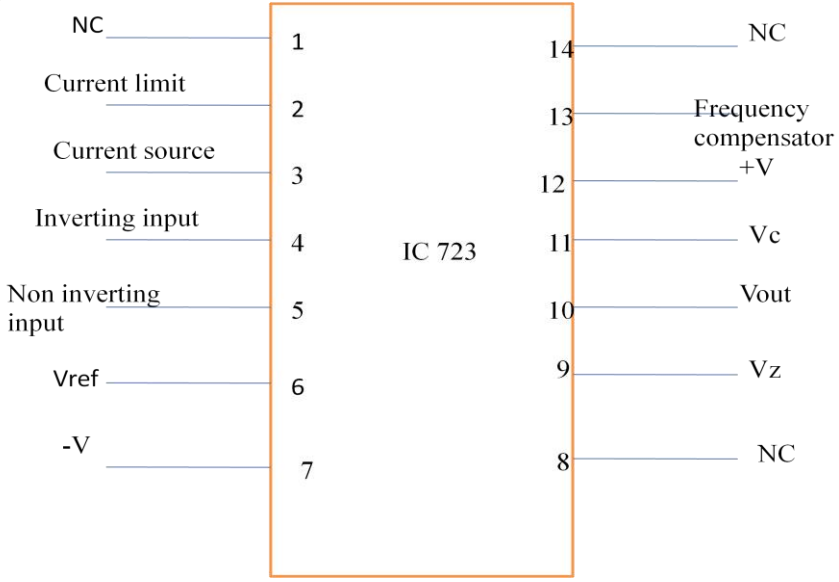

Fig 1.6 Pin diagram for IC 723

IC 723 VOLTAGE REGULATOR

Pin configuration

The 723 voltage regulator is commonly used for series voltage regulator applications. It can be used as both positive and negative voltage regulator. It has an ability to provide up to 150 mA of current to the load, but this can be increased more than 10A by using power transistors. It also comes with comparatively low standby current drain, and provision is made for either linear or fold-back current limiting. LM723 IC can also be used as a temperature controller, current regulator or shunt regulator and it is available in both Dual-In-Line and Metal Can packages. The input voltage ranges from 9.5 to 40V and it can regulate voltage from 2V to 37V.

Specifications:

1. Input voltage	40v max
2. Output voltage	2v to 37v
3. Output current	150mA
4. Input regulation	0.02%
5. Load regulation	0.03%
6. Operating temperature	55^0C to125^0C

f) THREE TERMINAL VOLTAGE REGULATORS

i)

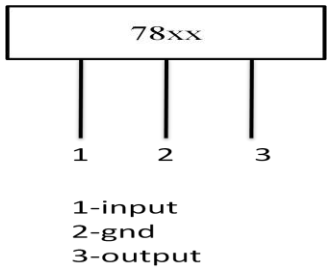

IC 78XX (Positive Voltage Regulators)

Pin configuration

Specifications

1. Input voltage	
For 5V to 18V regulated output	35V.
Up to 24V regulated output	40V.
2. Internal power dissipation	internally limited.
3. Storage temperature range	-65^0 C to 150^0 C.
4. Operating junction Temperature range	
µA7800	-55^0 C to 150^0 C.
µA7800C	0^0 C to 125^0 C.

ii)

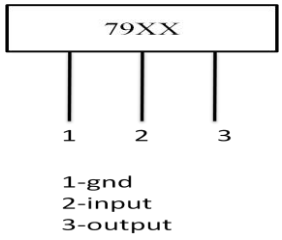

IC 79XX (Negative Voltage Regulators)

Pin configuration

Specifications:

1. Input voltage	
For -5v to -18v regulated output	-35V
For -24v regulated output	-40V
2. Internal power dissipation	internally limited
3. Storage temperature range	-65° C to 150° C
4. Operating junction temperature range	
µA7800	-55° C to 150° C
µA7800C	0° C to 125° C

RESULT:

The pin configurations, specifications & functioning of different integrated circuits used in the practical applications have been studied

EXPERIMENT NO: 2 **Date:**

APPLICATIONS OF OPERATIONAL AMPLIFIER (IC 741)

AIM: To design and study the operation of IC 741 Operational amplifier as

a) Adder
b) Subtractor
c) Comparator

APPARATUS REQUIRED:

1. Bread Board.
2. Function Generator
3. Cathode Ray Oscilloscope.
4. Digital Multimeter.
5. Regulated Power Supply (Dual Channel).
6. Connecting Wires.

COMPONENTS REQUIRED:

1. IC 741 :1No
2. Resistor……10kΩ :5No

CIRCUIT DIAGRAMS:

a)

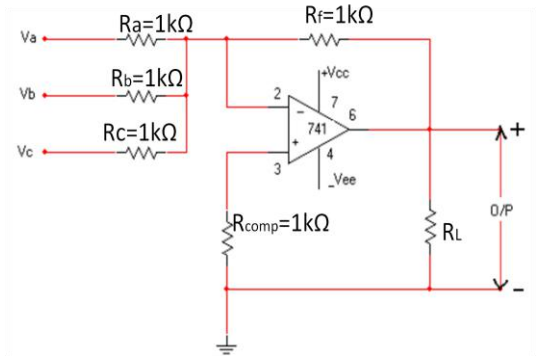

Fig 2.1 adder

b) SUBTRACTOR

ADDER

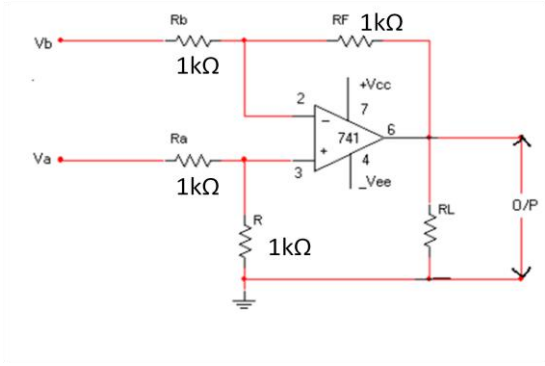

Fig 2.2 subatractor

c) COMPARATOR

i.

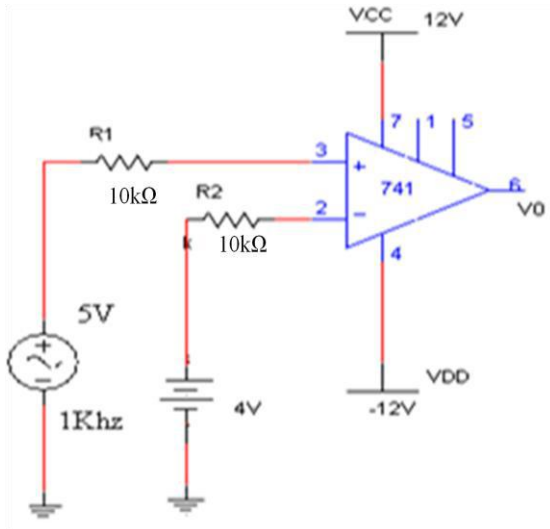

Fig 2.3 comparator

THEORY:

Non-Inverting Comparator

Adder:

A typical summing amplifier (Inverting Adder) with three inputs Va ,Vb & Vc applied at the inverting terminal of IC741 is shown in fig(1). The following analysis is carried out assuming that the Op-Amp is an ideal one, that is AOL = ∞, Ri = ∞ & R0=0; since the input bias current is assumed to be zero, there is no voltage drop across the resistor Rcomp and hence the non inverting input terminal is at ground potential.

The voltage at node 'A' is zero as the non- inverting input terminal is grounded. The nodal equation by KCL at node 'a' is given as

$$\frac{v_a}{R_a} + \frac{v_b}{R_b} + \frac{v_c}{R_c} + \frac{v_0}{R_f} = 0$$

$$v_0 = -(\left(\frac{R_f}{R_a}\right) v_a + \left(\frac{R_f}{R_b}\right) v_b + \left(\frac{R_f}{R_c}\right) v_c)$$

Case (1):- $R_a=R_b=R_c=R_f$

$$V_0 = - (V_a + V_b + V_c)$$

Case (2):- $R_a=R_b=R_c=3R_f$

$$V_0 = - (V_a + V_b + V_c)/3$$

Subtractor

A typical subtractor with two inputs Va & Vb applied at the non-inverting terminal & Inverting terminal of IC741 respectively is shown in fig(2). The following analysis is carried out assuming that the Op-Amp is an ideal one, that is AOL = ∞, Ri = ∞ & R0=0;

Let Ra = Rb= Rf = R,
V_O= Va – Vb

COMPARATOR:

A comparator is a circuit which compares a signal voltage applied at one input of an op-amp with a known reference voltage at the other input. It is basically an open loop op-amp with output ±Vsat as in the ideal transfer characteristics. It is clear that the change in the output state takes place with an increment in input Vi of only 2mv.This is the uncertainty region where output cannot be directly defined There are basically 2 types of comparators.

1. Non inverting comparator and.
2. Inverting comparator.

PROCEDURE:

Part-I

Adder

1. Connect the Adder circuit as shown in fig.1 with Ra = Rb = Rc = Rf = 10KΩ, RL =100KΩ and R = 250Ω on the CDS board
2. Switch 'ON' the power supply and apply + 15V to pin no.7 and -15V to pin no.4 of the IC741.
3. Apply the input voltages from the regulated supplies to the corresponding inputs at the inverting Input terminal of IC741 (pin no.2).
3. Connect the Digital Multimeter at the Output terminals (pin no.6), and note down the Output voltage and verify with theoretical values.
4. Repeat the above steps for different input voltages.

Subtractor

1. Connect the subtractor circuit as shown in fig.2 with Ra = R_b = R_f = R = 10KΩ and R_L =100KΩ on the CDS board
2. Switch 'ON' the power supply and apply + 15V to pin no.7 and -15V to pin no.4 of the
3. Apply the input voltages from the regulated supplies to the corresponding inputs at the inverting & non-inverting input terminals of IC741 (pin no.2 & 3 respectively).
4. Connect the Digital Multimeter at the Output terminals (pin no.6), and note down the output voltage and verify with theoretical values.
5. Repeat the above steps for different input voltages

Part-II

Comparator

1. Connect the comparator circuit as shown in fig.3.
2. Connect the 1MHz function generator to the input terminals. Apply 1V signal at non-inverting terminals of the op-amp IC741.
3. Connect the 20MHz C.R.O at the output terminals.

4. Keep 1V reference voltage at the Inverting terminal of the Op-amp. When Vin is less than the Vref, then output voltage is at –Vsat because of the higher input voltage at negative terminal. Therefore the output voltage is at logic low level
5. Now, Keep –1V reference voltage. When Vref is less than the Vin, then the output voltage is at +Vsat because of the higher input voltage at positive terminal. Hence, the output voltage is at logic high level.
6. Observe and record the output voltage and waveforms.

OBSERVATIONS
ADDER:

V_1(volts)	V_2(volts)	Theoretical V_0=-(V_1+V_2)	Practical V0 =-(V_1+V_2)

SUBTRACTOR:

V_1(volts)	V_2(volts)	Theoretical V_0=(V_1-V_2)	Practical V0 =(V_1-V_2)

<u>Observations for comparator:</u>
Input signal
Amplitude = Time period =
Output signal
Amplitude = Time period =

EXPECTED WAVEFORMS FOR COMPARATOR:

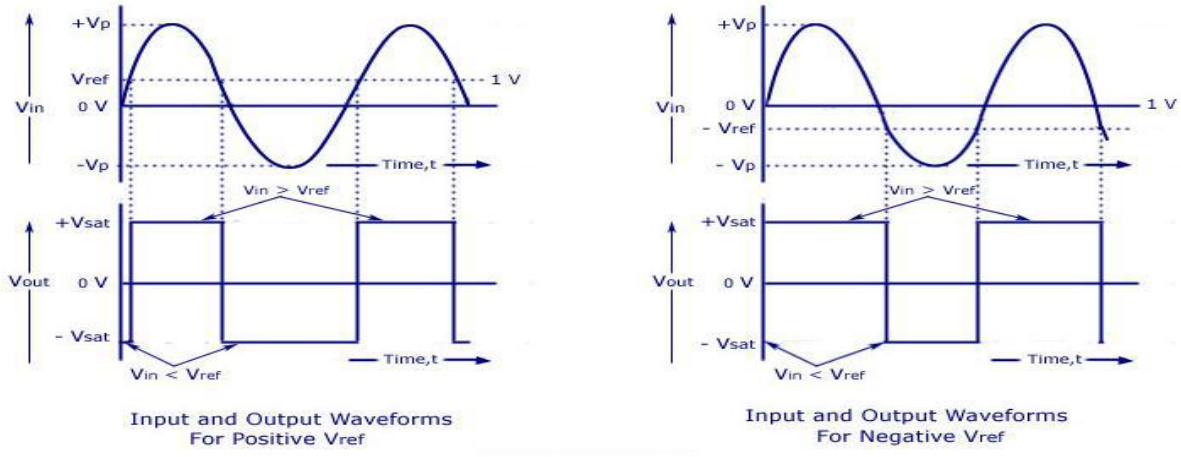

Fig 2.4 output wave form of a non inverting comparator for $+v_{ref}$ and -Vref

PRECAUTIONS:
1. Make null adjustment before applying the input signal.
2. Maintain proper Vcc levels.

Applications of adder and subtractor:
1. Digital signal processing
2. Communication

Applications of comparator:
1. Zero crossing detector
2. Level detector
3. Time marker generator
4. Window detector

RESULT:

Adder and Subtractor are designed using 741 Op – Amp and the experimental results were compared with the theoretical values.

Applied input signal is compared with reference voltages in a comparator using 741 Op – Amp and the corresponding waveforms were noted.

REVIEW QUESTIONS:

1. Draw an Op- amp circuit whose output VO = V1+ V2 – V3 –V4.
2. Show that the o/p of an n-input inverting adder is V0 = - (Va +Vb + … + Vn)
3. Draw the circuit of non-inverting adder with 3 inputs and find the o/p Voltage V0.
4. Design a mixed adder for V0=V1+2V2-V3-5V4.
5. Design a subtractor for V0 = Va - 5Vb -2Vc
6. Applications of comparator.
7. Applications of adder and subtractor.

Redraw circuit:

GRAPH

GRAPH

EXPERIMENT NO: 3 **Date:**

INTEGRATOR AND DIFFERENTIATOR

AIM: To design, construct and verify the response of

a) Integrator using Op-amp IC741 for sine and square wave inputs at 1 KHz frequency.
b) Differentiator using Op-amp IC741 for sine and square wave inputs at 1 KHz frequency.

APPARATUS REQUIRED:

1. Bread Board / CDS Board.
2. Function Generator (1MHz).
3. Cathode Ray Oscilloscope (20MHz/30 MHz)
4. Regulated Power Supply (Dual Channel).
5. Connecting Wires.

COMPONENTS REQUIRED:

IC 741	1No
Resistor-------1kΩ	1No
10kΩ	2No
100kΩ	1No
Capacitor-----0,1µf	1No

CIRCUIT DIAGRAMS:

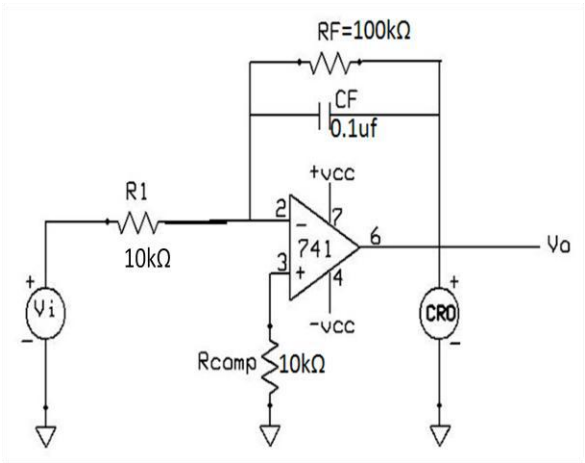

Fig 3.1 Integrator

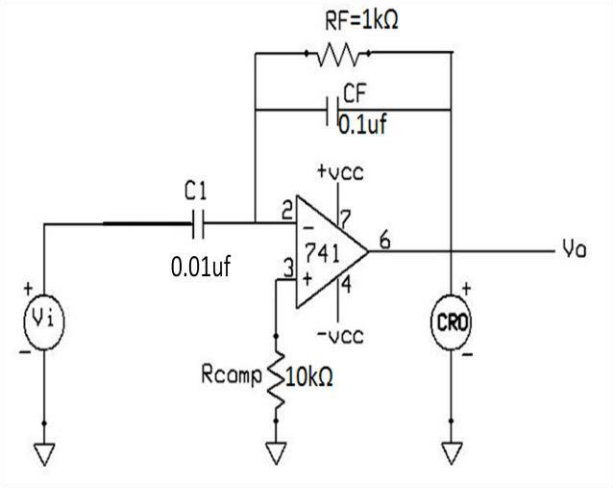

Fig 3.2 Differentiator

THEORY:

The integrator

A circuit in which the output voltage waveform is the integration of the input is called integrator. $V_0=-1/R_4C_1$

The above equation indicates that the output voltage is directly proportional to the negative

integral of the input voltage and inversely proportional to the time constant R1CF. For Example if the input is a sine wave, the output will be a cosine wave or if the input is a square wave, the output will be a triangular wave.

1. When the input signal frequency is ZERO, the integrator works as an open – loop amplifier. This is because of the capacitor C_F acts as an open circuit ($X_{CF} = 1/\omega CF$ = infinite for f=0).
2. Therefore the ideal integrator becomes unstable & suffers with low frequency noise. To overcome this problem R_F is connected across the feedback capacitor C_F. Thus RF limits the low-frequency gain and hence minimizes the variations in the output voltage.
3. Frequency f_b at which the gain of the integrator is 0 dB, is given by

$$f_b = 1/2\pi R1CF$$

4. Both the stability and the low – frequency roll-off problems can be corrected by the addition of a resistors R_F in the feedback path.

NOTE: The input signal will be integrated properly if the time period T of the input signal is greater than or equal to R_FC_F.

The Differentiator

The differentiator circuit performs the mathematical operation of differentiation. That is the output waveform is the derivative of the input waveform. Therefore

$$V_O = R_f C_1 \ dVin / dt$$

1. The above equation indicates that the output voltage is directly proportional to the derivative of the input voltage and also proportional to the time constant R_FC_1.
2. For Example if the input is a sine wave, the output will be a cosine wave or if the input is a square wave, the output will be spikes.
3. The reactance of the circuit increases with increase in frequency at a rate of 20dB/ decade. This makes the circuit unstable. In other words the gain of an ideal differentiator circuit is direct dependent on input signal frequency. Therefore at high frequencies ($f=\infty$), the gain of the circuit becomes infinite making the system unstable.
4. The input impedance XC1 decreases with increase in frequency, which makes the circuit very susceptible to high frequency noise.
5. The frequency response of the basic differentiator is shown in fig 3.4 In this fig fa is the frequency at which the gain is 0 dB.

$$fa = 1/2\pi R_FC_1$$

6. Both the stability and the high – frequency noise problem can be corrected by the addition of two components R_1 and C_F as shown in fig 3.2.The frequency response of which is shown in fig 3.4. From f to fa the gain decreases at 40dB/decade. This 40 dB/decade change in gain is caused by the R_1C_1 and R_FC_F combinations.

NOTE: The input signal will be differentiated properly if the time period T of the input signal is greater than or equal to $R_F\ C_1$.

PROCEDURE:

Integrator

1. Connect the circuit as shown in fig 3.1 on the breadboard.
2. Switch 'ON' the power supply and apply + 15V to pin no.7 and -15V to pin no.4 of the IC741.

3. Apply a sine wave input signal of 2V peak-to-peak amplitude at 1 KHz frequency from the function generator (at pin no.2 of the IC741).
4. Connect the C.R.O at (pin no.6) the output terminals.
5. Observe and plot the input & output voltage waveforms.
6. Measure the output voltage (Vo) from the experimental results.

Differentiator

1. Connect the circuit as shown in fig 3.2 on the breadboard.
2. Switch 'ON' the power supply and apply + 15V to pin no.7 and -15V to pin no.4 of the IC741.
3. Apply a sine wave input signal of 2V peak-to-peak amplitude at 1 KHz frequency from the function generator (at pin no.2 of the IC741).
4. Connect the C.R.O at (pin no.6) the output terminals.
5. Observe and plot the input & output voltage waveforms.
6. Measure the output voltage (Vo) from the experimental results.

EXPECTED WAVEFORMS:

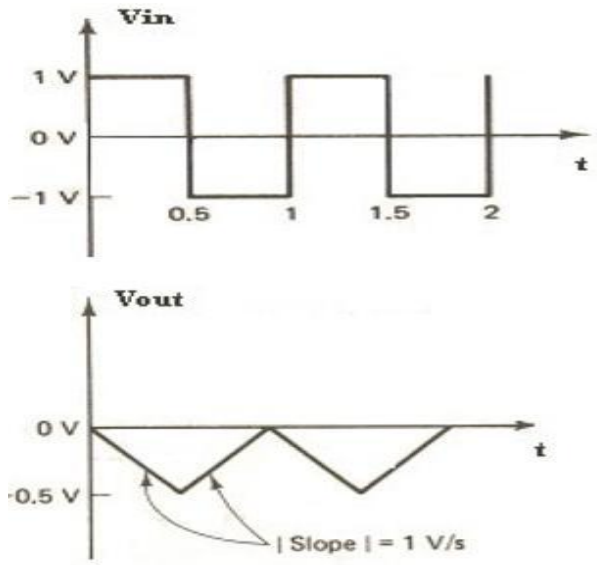

Fig 3.3 Output waveform of Integrator

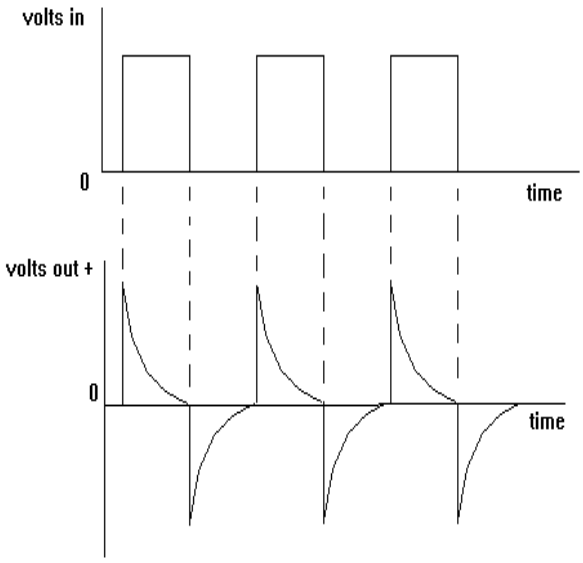

Fig 3.4 Output waveform of Differentiator

<u>Observations for integrator:</u>

Input signal

Amplitude = Time period =

Output signal

Amplitude = Time period =

<u>Observations for differentiator:</u>

Input signal

Amplitude = Time period =

Output signal

Amplitude = Time period =

Applications of integrator:
1. In the analog computers
2. In solving differential equations
3. In analog to digital converters
4. In various signal wave shaping circuits
5. In ramp generators

Applications of differentiator:
1. In wave shaping circuits
2. as a rate of change detector in FM demodulators

RESULT: The Integrator & Differentiator circuits were constructed using IC 741 and verified their response for sine & square wave inputs.

REVIEW QUESTIONS:
1. Show that the output of a differentiator is differential of input.
2. Show that the output of a integrator is integral of input.
3. Mention the difference between practical integrator and ideal Integrator.
4. Explain the frequency response of an integrator.
5. What type of output waveform is obtained when a triangular wave is applied to integrator circuit and also to Differentiator circuit?
6. A low frequency differentiator is desired for a particular application to Perform the operation Vo (t) =-0.001 dvi(t)/dt . Determine the suitable design of differentiator circuit for the periodic signal with a frequency of 1 KHz.
7. What are the applications of integrator?

Redraw circuit:

GRAPH

GRAPH

EXPERIMENT NO: 4 **Date:**

FREQUENCY RESPONSE OF LOW PASS AND HIGH PASS ACTIVE FILTERS

AIM: To design, construct and plot the frequency response of

a) First order low pass filter with cut-off frequency of 5 KHz
b) First order high pass filter with a cut-off frequency of 1 KHz.

APPARATUS REQUIRED:

1. Bread Board / CDC Board.
2. Function Generator (1MHz).
3. Cathode Ray Oscilloscope (20MHz/30 MHz)
4. Regulated Power Supply (Dual Channel).
5. Connecting Wires.

COMPONENTS REQUIRED:

IC 741	1No
Resistor-------1kΩ	1No
10kΩ	2No
4.7kΩ	1No
Capacitor-----0.1µf	1No

CIRCUIT DIAGRAMS:

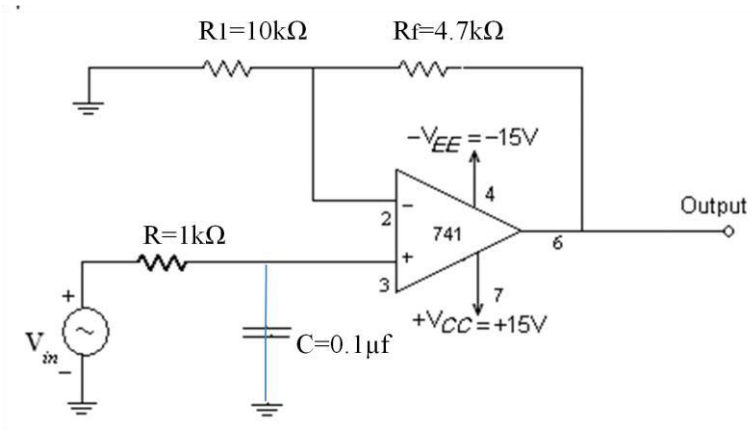

Fig 4.1 Low pass filter

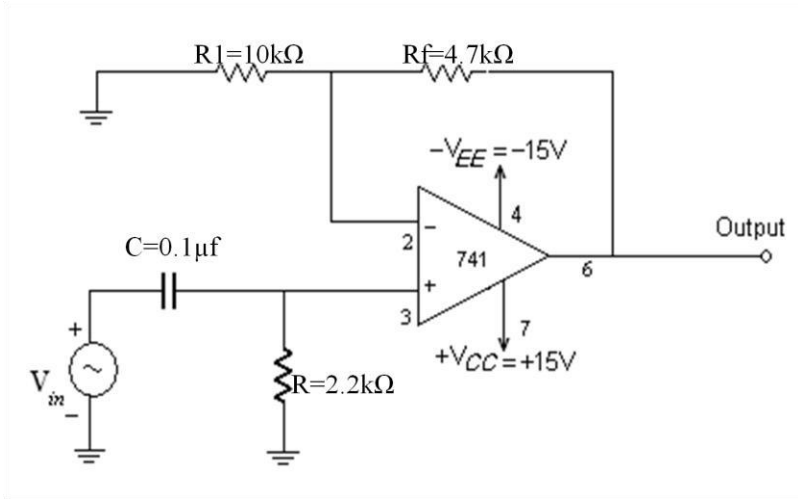

Fig 4.2 High pass filter

THEORY:

A first order filter consists of a single RC network connected to the non-inverting input terminal of the op-Amp as shown in the figure. Resistors R_1 & R_f determine the gain of the filter in the pass band. Components R & C determine the cutoff frequency of the filter.

Low-Pass filter: The circuit of 1st order low-pas filter is shown in fig.1 & its frequency response is as shown in the fig3. The dashed curve in the fig 4.3 indicates the ideal response & solid curve indicates practical filter response. It is not possible to achieve ideal characteristics. However with special design techniques (Higher order filters) it is possible to closely approximate the ideal response. Active filters are typically specified by the voltage transfer function,

H(s) = V0 (s)/ Vi(s)…… (1) (under steady state conditions)

High Pass Filter: The circuit of 1st order high pass filter is shown in fig.2 & its frequency response is as shown in the fig4.4 the dashed curve in the fig 4.4 indicates the ideal response & solid curve indicates practical filter response. When an input signal is applied to High pass filter, the signals at high frequencies are passed through circuit and signals at low frequencies are rejected. That is the signal which are having frequencies less than the lower cutoff frequency f_L are rejected and the signal with frequency greater the lower cut off frequency f_L are passed through the circuit. That is

1. For $f > f_L$, Vo(s) /Vi(s) = Maximum and is called as pass band.
2. For $f < f_L$, Vo(s) /vi(s) = 0 and is called as the stop band

PROCEDURE:

1. Connections are made as per the circuit diagram.
2. Apply sine wave of amplitude $4V_{p-p}$ to the non inverting input terminal.
3. Values the input signal frequency.
4. Note down the corresponding output voltage.
5. Calculate gain in db.
6. Tabulate the values.
7. Plot a graph between frequency and gain.
8. Identify stop band and pass band from the graph

OBSERVATIONS:

Low Pass Filter

Input signal amplitude:

Frequency(Hz)	$V_{0(V)}$	Gain =(V0/Vi)	Gain in db= 20log(V0/Vi)

High Pass Filter

Input signal amplitude:

Frequency(Hz)	$V_{0(V)}$	Gain =(V0/Vi)	Gain in db= 20log(V0/Vi)

EXPECTED WAVEFORMS:

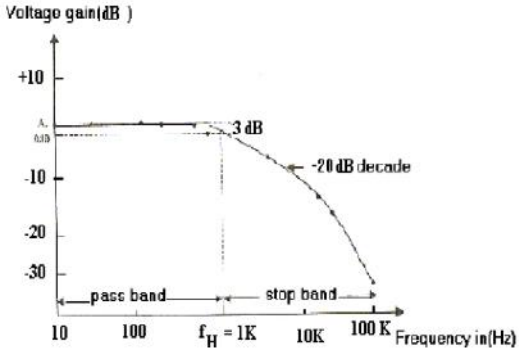

fig 4.3 Frequency response of 1st Order LPF

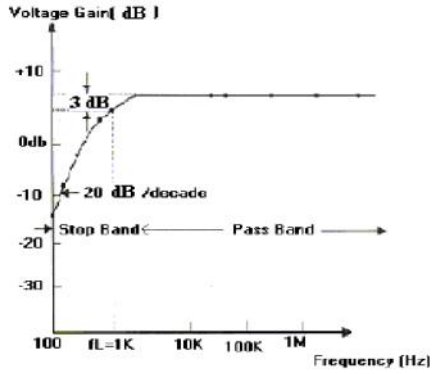

fig 4.4 Frequency response of 1st Order HPF

Applications of filters:

1. In communications systems, use filters to suppress noise, to isolate a single communication from many channels, to prevent spillover of adjacent bands, and to recover the original message signal from modulated signals.

2. In instrumentation systems, engineers use filters to select desired frequency components or eliminate undesired ones. In addition, we can use these filters to limit the bandwidth of analog signals before converting them to digital signals. You also need these filters to convert the digital signals back to analog representations.

3. In audio systems, engineers use filters in crossover networks to send different frequencies to different speakers. In the music industry, record and playback applications require fine control of frequency components.

4. In biomedical systems, filters are used to interface physiological sensors with data logging and diagnostic equipment.

RESULT: The first order LPF & HPF are designed for a chosen cutoff frequency and the frequency response curves were plotted between voltage gain (dB) and frequency (Hz).

REVIEW QUESTIONS:

1. List the advantages of active filters over passive filter.
2. Derive f_H of second order LPF.
3. Draw the frequency response for ideal and practical of all types of filters.
4. Design a first order low pass filter for 2 KHz frequency.
5. Draw the ideal and practical frequency response characteristics of high pass filter.
6. What are the applications of LPF and HPF?

Redraw circuit:

SEMILOG

SEMILOG

EXPERIMENT NO: 5 **Date:**

FREQUENCY RESPONSE OF BAND PASS AND BAND REJECT ACTIVE FILTERS

AIM: To design, construct and study the frequency response of
a) Band pass filter
b) Band reject filter

APPARATUS REQUIRED:
1. Bread Board / CDS Board.
2. Function Generator
3. Cathode Ray Oscilloscope
4. Regulated Power Supply (Dual Channel).
5. Connecting Wires.

COMPONENTS REQUIRED:

IC 741	1No
Resistor-------1kΩ	1No
10kΩ	2No
4.7kΩ	1No
Capacitor-----0.1µf	1No

CIRCUIT DIAGRAMS: BAND PASS FILTER

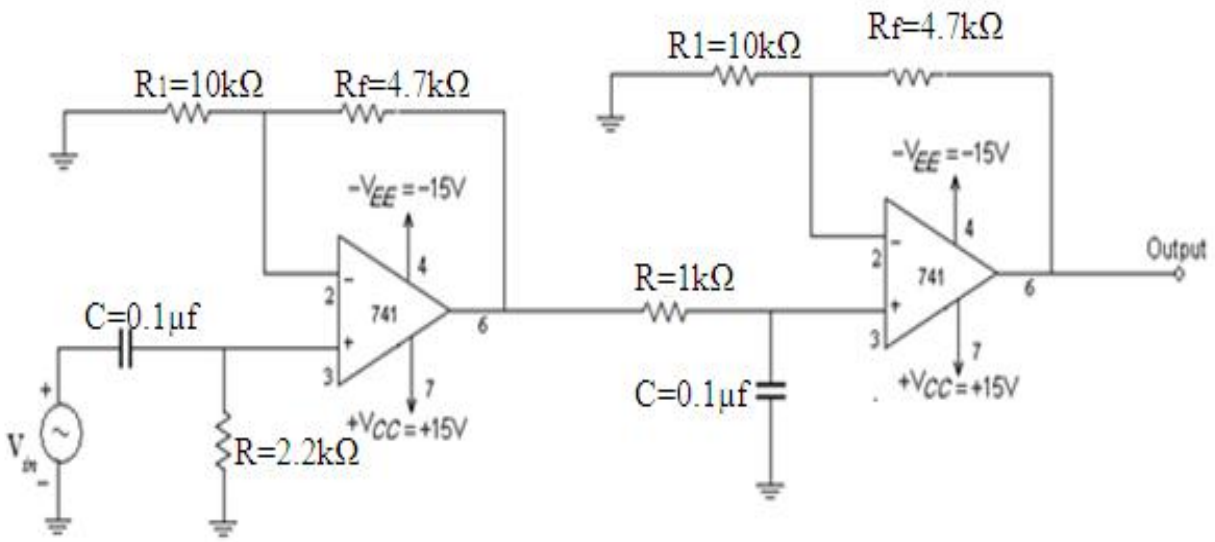

Fig 5.1 Band pass filter

BAND REJECT FILTER

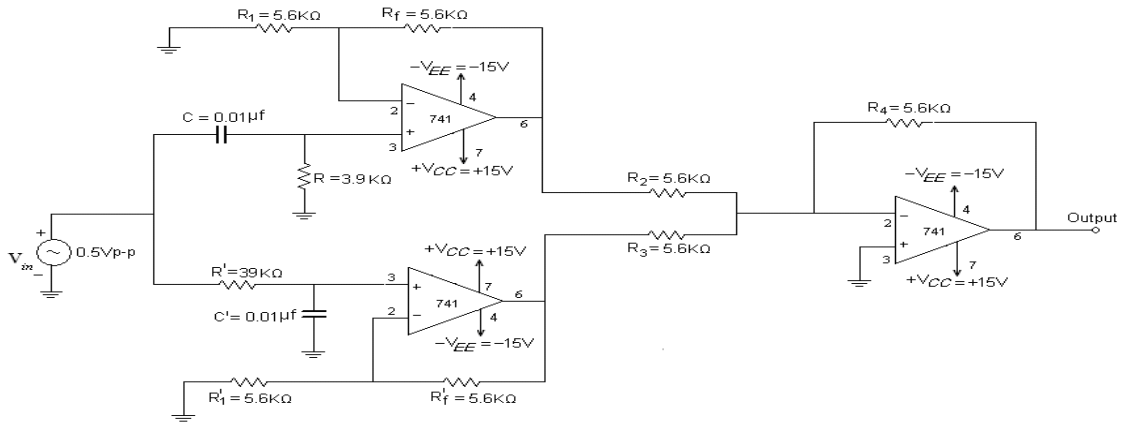

Fig 5.2 Band reject filter

THEORY:
BAND PASS FILTER:

A Band Pass Filter (BPF) has a pass band between the lower cut-off frequency, f_L & the higher cut-off frequency f_H, such that $f_H > f_L$. When the input frequency is zero, the gain of the filter will be zero. As the input signal frequency increases from zero to f_L, the gain will increase at a rate 20dB/decade up to 3dB less than its maximum value. If the input signal frequency increases beyond f_L, the gain will reach its maximum value and remains constant up to high frequencies as shown in the Fig 5.3. When the input signal frequency reaches the higher cut-off frequency, f_H, the gain will fall 3dB less from its maximum value. If the input signal frequency increases beyond f_H, the gain will decreases to zero at rate of 20dB/decade. After reaching the total pass band region, the gain of the filter is constant up to its designed f_H (high cut off frequency).

There is a phase shift between input and output voltages of BPF as a function of frequency in its Pass Band region. This filter passes all frequencies equally well i.e. the output and input voltages are equal in amplitude for all frequencies. This highest frequency up to which the input and output amplitudes remain equal is dependent of the unity gain bandwidth of Op – Amp. At this frequency, the phase shift between input and output becomes maximum.

BAND REJECT FILTER:

A Band Reject Filter (BRF) has a stop band between the cutoff frequencies f_H & f_L such that $f_H < f_L$. When the input signal frequency is zero, the gain of the BPF will be maximum and will remains constant as the input signal frequency increases. At the higher cut off frequency f_H, the gain becomes 3dB less than its maximum value. As the input signal frequency increases beyond f_H, the gain of the filter decreases & becomes zero at the central (f_C) or operating frequency (f_O). After this center frequency f_C, the gain increases to 3dB less than its maximum value at the lower cut-off frequency, f_L. As the input signal frequency increases beyond f_L the gain increases to the maximum value and becomes constant.

There is a phase shift between input and output voltages of BPF in its "Pass band region". This filter passes all the frequencies equally well i.e. output and input voltages are equal in (magnitude) amplitude for all frequencies. This highest frequency up to which the input and output amplitude remains equal is dependent on the unity gain bandwidth of the Op- Amp. However at this

frequency, the phase shift between the input and output is maximum.

PROCEDURE:

1. Make the circuit connection as shown in figure.
2. Connect the signal generator to input terminals. And connect the C.R.O at output terminals of the trainer & switch on the trainer.
3. Apply the input signal frequency from 100Hz to 10 KHz.
4. Record the input frequency, Input voltage and Output voltage. Find the gain of the B.P.F using the formula. The gain magnitude in dB is equal to 20 Log (Vo/Vi).

OBSERVATION TABLES: Band Pass Filter:

Input signal amplitude:

Frequency(Hz)	V_0(V)	Gain =(V0/Vi)	Gain in db= 20log(V0/Vi)

Band Reject Filter:

Input signal amplitude:

Frequency(Hz)	V_0(V)	Gain =(V0/Vi)	Gain in db= 20log(V0/Vi)

EXPECTED WAVEFORMS:

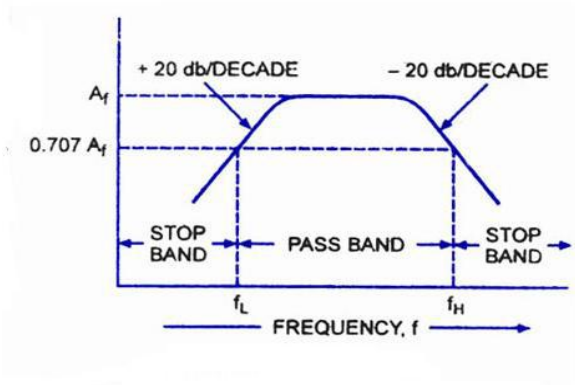

Fig 5.3 frequency response for band pass filter

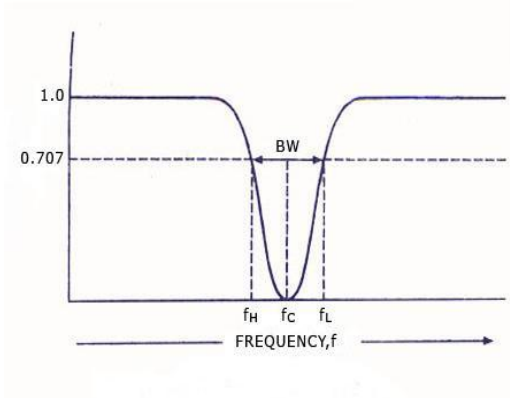

Fig 5.4 frequency response for band reject filters

RESULT: The band pass & band reject filters have been designed for chosen f_L, f_H and frequency responses were plotted between voltage gain (in dB) and input frequency.

REVIEW QUESTIONS:

1. Mention the applications of Band pass filters.
2. Mention the differences between wide band and narrow band filters.
3. What is all pass filters.
4. Explain why the band pass filter is called multiple feedback filter.
5. Define pass band, stop band attenuation band with respect to filter response.
6. Define a filter and discuss its general characteristics.
7. Explain the difference between active and passive filters.
8. What is the difference between narrow band reject filter and wide band reject filter?
9. What are the allocations of band pass and band reject filters?
10. Design a band pass filter with an upper cutoff frequency of 3Khz and a lower cut off frequency of 1Khz.

Redraw circuit:

SEMILOG

SEMILOG

EXPERIMENT NO: 6 **Date:**

IC 741 Oscillator Circuits –RC Phase Shift and Wein Bridge Oscillators.

AIM: To study the Operation of Wein – Bridge Oscillator and RC phase shift oscillator using IC 741 Op-Amp and to determine the frequency of Oscillations.

APPARATUS REQUIRED:

1. CDS Board/ Bread Board
2. Regulated DC power Supply
3. C.R.O
4. Connecting patch chords

COMPONENTS REQUIRED:

IC 741	1No
Resistor-------1kΩ	4No
1.5kΩ	2No
15kΩ	1No
100kΩ	1No
Capacitor-----0.1µf	3No

CIRCUIT DIAGRAM:

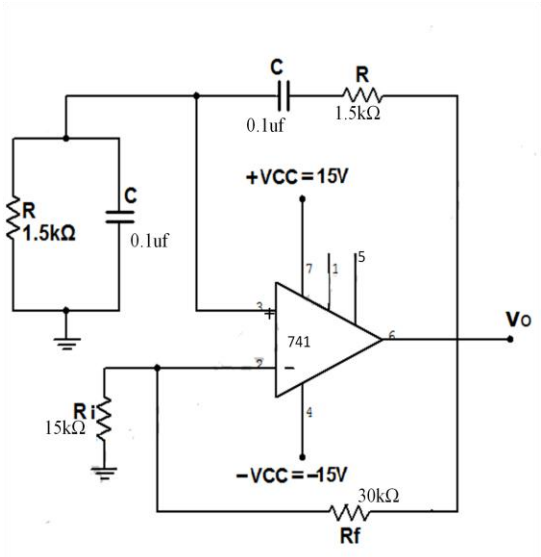

Fig 6.1 Wein bridge oscillators

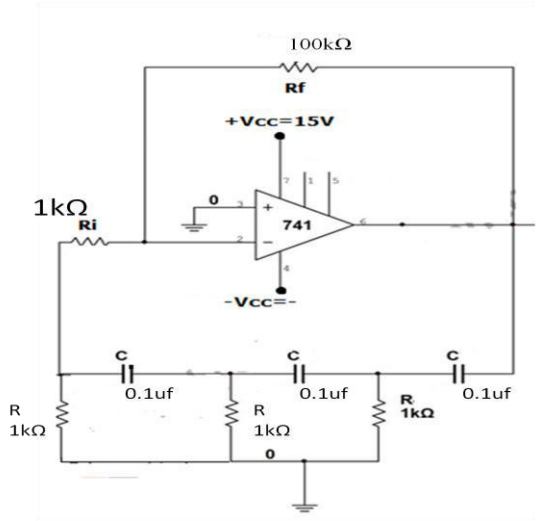

Fig 6.2 RC phase shift oscillator

THEORY:
Wein bridge oscillator:

The most commonly used audio frequency oscillator is weinbridge oscillator. From the figure shown above it may be noted that the feedback signal in the circuit is connected to the positive terminal so that the Op-Amp is working as a non-inverting amplifier. Therefore the feedback network needs not to provide any phase shift. The circuit can be viewed as a weinbridge

with a series RC network in one arm and a parallel RC network in the adjoining arm. The addition of zero phases around the circuit is achieved by balancing the bridge.
The frequency of the oscillations in Wein Bridge is given by

$$F_0 = 1/ 2\pi RC$$

At F_O, The feedback factor β is equal to 1/3. Therefore for sustained oscillation, the amplifier must have a gain of precisely 3. However from practical point of view, A_V may be slightly less or greater than 3. For A_V <3 the oscillations will either die down or fail to start when power is first applied and for A_V >3, the oscillations will be growing.

RC phase shift oscillator:

Phase shift oscillator which consists of an Op-Amp as the amplifying stage & three RC cascaded networks as the feedback circuit that provides feedback voltage from the output back to the input of the amplifier. The output is used in inverting mode. Therefore any signal that appears at the inverting terminal is shifted by 180^0 phase shift required for oscillation is provided by the cascaded RC networks. Thus the total phase shift of the cascaded RC networks is exactly 360^0 or 0^0. At some specific frequency when the phase shift of the cascaded RC network is exactly 180^0 and the gain of the amplifier is sufficiently large and circuit oscillates at that frequency.

$$\frac{R_f}{R_1} = 29 \quad => \quad R_f = 29R_1$$

Thus the circuit will produce a sinusoidal waveform of frequency f_o if the gain is 29 and the total phase shift around the circuit is exactly 360^0.

PROCEDURE:

Wein bridge oscillator:

1. Connect the circuit as shown in the figure1.
2. Connect the C.R.O at the output terminals and observe the output waveform.
3. Record the output waveform and measure the practical frequency from the waveform.
4. For different values of R, calculate theoretical frequency using the formula $F_O = 1/ 2\pi RC$ and also measure the frequency of output signal from the waveform.
5. Compare the theoretical and practical frequencies of the output signal.

RC phase shift oscillator:

1. Connect the circuit as shown in figure1.
2. Connect Oscilloscope at output terminals V_0 observe the output sine wave.
3. Record the output waveform and measure the practical frequency of the output waveform.
4. From the given values of R & C calculate theoretical frequency using the formula $f=1/2\pi RC\sqrt{6}$.
5. Compare the theoretical and practical frequencies.

Observations for Wein bridge oscillator:

Output signal

Amplitude = Time period =

S.NO	R (in Ohms)	C (in μF)	f theoretical = 1/2∏RC (in Hz)	f practical (in Hz)

RC phase shift oscillator:

Output signal

Amplitude = Time period =

S.NO	R (in Ohms)	C (in µF)	f theoretical = 1/2∏RC√6 (in Hz)	f practical (in Hz)

EXPECTED WAVEFORMS:

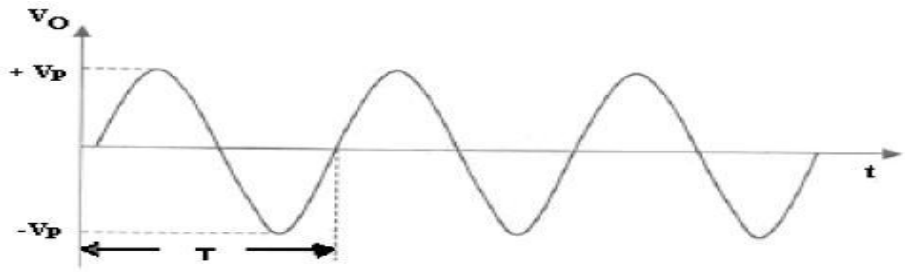

RESULT: Operation of Wein –Bridge and RC phase shift oscillators using IC 741 Op-Amp is studied and frequency of the oscillations is determined.

REVIEW QUESTIONS:

1. State Barkhausen criterion for oscillations.
2. Derive the frequency of oscillations and gain of wein bridge oscillator.
3. List out different types of oscillators.
4. What is the phase shift provided by each RC section at the frequency of oscillation?
5. On what factors does the oscillator frequency depend on?
6. What type of feedback does the phase shift RC network provide?
7. List out the applications of RC phase shift oscillator and wein bridge oscillator.
8. Design an RC phase shift oscillator with a frequency of 2Khz.

Redraw circuit:

GRAPH

EXPERIMENT NO: 7 **Date:**

FUNCTION GENERATOR USING IC 741 OP – AMP

AIM: Study of op-Amp as function generator that produces various specific waveforms for test purpose over a wide range of frequencies.

APPARATUS:

1. Function Generator Trainer kit.
2. C. R.O.
3. Digital Multimeter.
4. Connecting Wires.

CIRCUIT DIAGRAM:

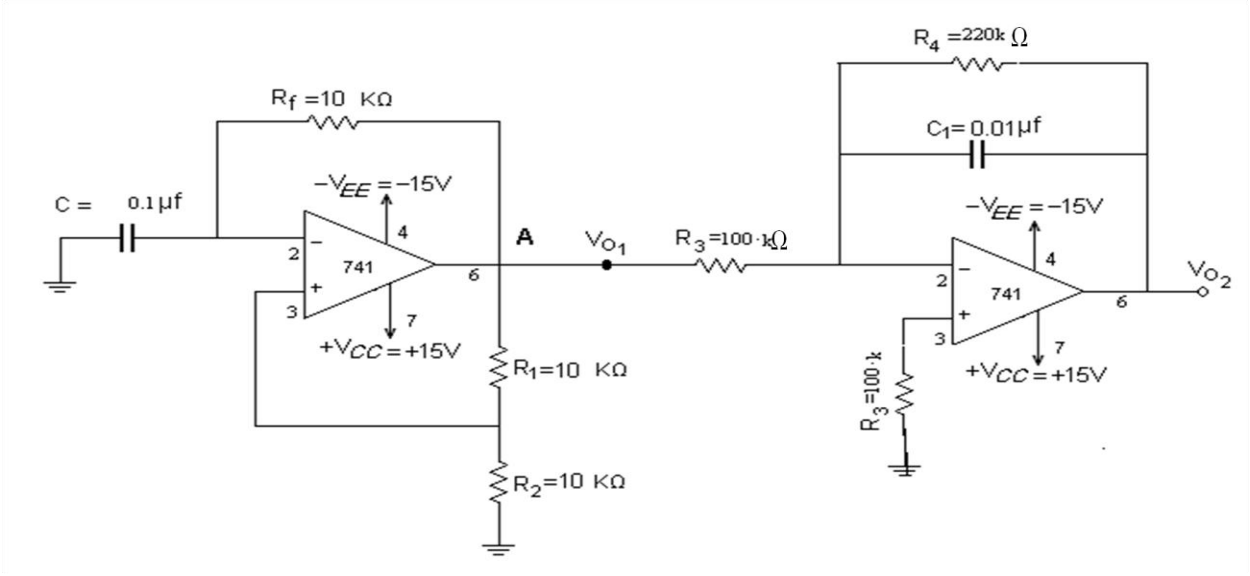

Fig 7.1 Function generator using ic 741 op – amp

THEORY:

Function generator is a signal generator that produces various specific waveforms for test purposes over a wide range of frequencies. In laboratory type function generator generally one of the functions (sine, square & triangle) is generated using dedicated chips or standard circuits and converts it in to required signal.

This consists of

1. Sine wave generator Using IC 741.
2. Square wave generator (Astable Multivibrator using IC 741)
3. Active integrator using IC 741

SQUARE WAVE GENERATOR (ASTABLE MULTIVIBRATOR)

In comparison to sine wave oscillations, square wave signals are generated when the Op-Amp is forced to operate in saturated region. That is the output of the Op-Amp is forced to swing between +Vsat & -Vsat, resulting in square wave output. The circuit arrangement of a square wave generator using IC 741 is shown in fig.

TRIANGULAR WAVE GENERATOR:

The circuit arrangement of a triangular wave generator is shown in Fig.2. A square wave from the square wave generator is fed to the integrator. The RC time constant of the integrator has been chosen in such a way that it is very small value compared to the time period of the incoming square wave. For the basic operation of integrator, it is known that the output of the integrator for a given square wave input is a triangle wave.

PROCEDURE:

1. Connect trainer kit to the 230V AC mains and switch on the supply.
2. Observe the output of the sine wave generator. If signal is not coming or distorted in shape adjust the gain trim pot provided on the kit until a good signal is obtained. Measure the signal frequency using Oscilloscope.
3. Observe the output of the square wave generator and measure the output signal frequency.
4. Observe the output of the Integrator (triangular wave generator) by varying the input signal frequency (square wave is internally connected to the circuit).
5. Measure the frequency of the triangular wave using CRO.

WAVEFORMS:

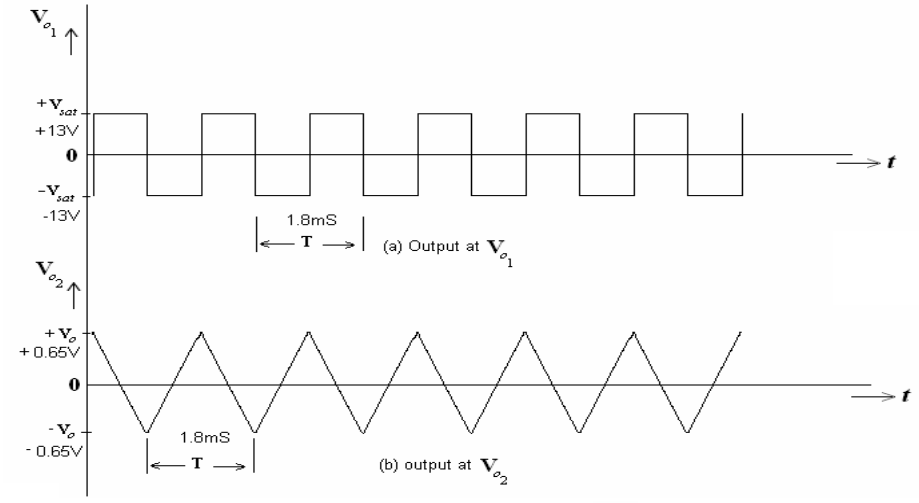

Fig 7.2:expected output waveforms of function generator

Observations:

Square wave Output signal

Amplitude = Time period =

Triangle wave Output signal

Amplitude = Time period =

Applications:
1. square wave generators
2. triangular wave generators
3. sine wave generators

RESULT: Hence studied op-Amp as function generator that produces Sine, square and triangular waveforms for test purpose over a wide range of frequencies.

REVIEW QUESTIONS:
1. What are the different types of function generators IC's?
2. What type of output waveforms is obtained from function generator?
3. What is the advantage of using OP-AMP as an oscillator?
4. Why do we call sine to square wave converter as zero crossing detectors?
5. What happens when a negative reference voltage is applied at the non-inverting terminal of a square wave generator?
6. How do you vary the frequency and amplitude of different waveforms obtained from function generator.
7. What are the applications of function generator?

Redraw circuit:

GRAPH

EXPERIMENT NO: 8 **Date:**

MONOSTABLE MULTIVIBRATOR USING 555 TIMER

AIM: To design a Monostable Multivibrator using 555 timer to get 10msec. pulse output.

APPARATUS REQUIRED:

1. C.R.O
2. Regulated DC power Supply
3. Function generator
4. CDS Board/ Bread Board.
5. Connecting patch chords.

COMPONENTS REQUIRED:

IC 555	1No
Resistor-------10kΩ	1No
Capacitor-----0.1µf	1No
0.01µf	1No

CIRCUIT DIAGRAM:

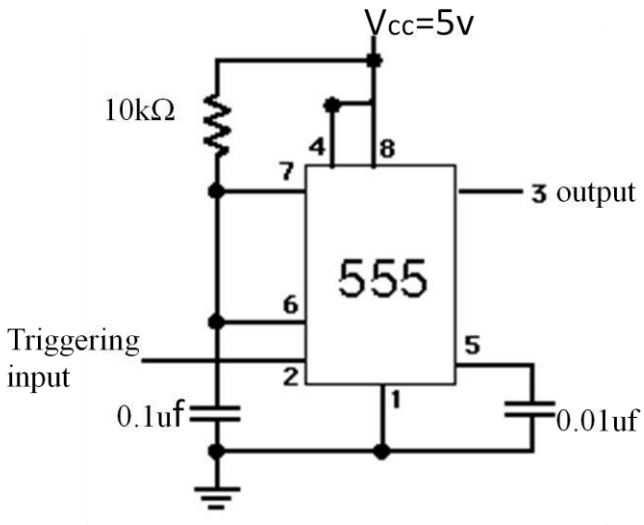

Fig 8.1: circuit diagram of monostable multivibrator

THEORY:

The 555 Timer is used in number of applications; it can be used as monostable, astable multivibrators, DC to DC converters, digital logic probes, analog frequency meters, voltage regulators and time delay circuits.

The IC 555 timer is 8-pin IC and it can operate in free- running (Astable) mode or in one-shot (Monostable) mode. It can produce accurate and highly stable time delays or oscillations. Monostable can also be called as One-shot Multivibarator. Fig 1.2 shows the Pin configuration of

Monostable Multivibrator. When the output is low, the circuit is in stable state, Transistor Q1 is ON and capacitor C is shorted out to ground. However, upon application of a negative trigger pulse to pin-2, transistor Q1 is turned OFF, which releases short circuit across the external capacitor and drives the output High. The capacitor C now starts charging up toward Vcc through R. However, when the voltage across the external capacitor equals 2/3 Vcc, the output of comparator1 switches from low to high, which inturn drives the output to its low state. The output, Q of the flip flop turns transistor Q1 ON, and hence, capacitor C rapidly discharges through the transistor. The output of the Monostable remains low until a trigger pulse is again applied. Then the cycle repeats. Fig (2) shows the trigger circuit & Fig.3 shows trigger input, output voltage and capacitor voltage waveforms.

Pulse width of the trigger input must be smaller than the expected pulse width of the output waveforms. Trigger pulse must be a negative going input signal with amplitude larger than 1/3 Vcc. The time during which the output remains high is given by

$$tp = 1.1RC$$

Once triggered, the circuit's output will remain in the high state until the set time tp elapses. The output will not change its state even if an input trigger is applied again during this time interval tp.

DESIGN:

Step 1: Choose C=1μF.
Step 2: Since in monostable multivibrator, tp=1.1RC. Therefore R= tp / 1.1C
Step 3: Using equations, design the value of R.

PROCEDURE:

1. Connect the 555 timer in Monostable mode as shown in fig.8.1
2. Connect the C.R.O at the output terminals & observe the output.
3. Apply external trigger at the trigger input terminal (PIN 2) and observe the output of Monostable Multivibrator.
4. Record the trigger input, voltage across the capacitor & output waveforms and measure
5. The output pulse width. Verify results with the sample output waveforms as shown in fig
6. Calculate the time period of pulse (tp =1.1RC) theoretically & compare it with practical values.

OBSERVATION TABLE:

S.No	Theoritical value of o/p pulse width (in m.sec) $t_p = 1.1\,RC$	Practical value of output pulse width(in m.sec

EXPECTED WAVEFORMS:

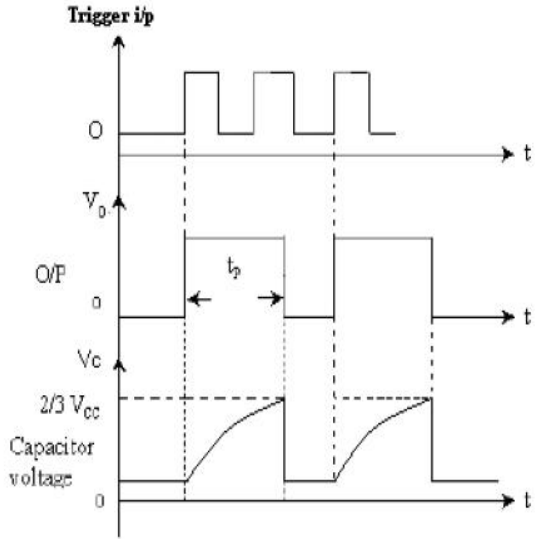

Fig8.2: expected waveforms of monostable multivibrator

Observations:

Trigger input

Amplitude = Time period =

Square wave Output signal

Amplitude = Time period =

Triangle wave Output signal

Amplitude = Time period =

Applications:

1. Frequency divider
2. Pulse width modulation
3. Linear ramp generator
4. Missing pulse detector

RESULT: Hence designed & studied 555 timer as a Monostable multivibrator and also theoretical & Practical of time period values of the output waveform are compared.

REVIEW QUESTIONS:

1. List the important features of the 555 Timer.
2. Define Duty cycle.
3. Consider the Monostable multivibrator with R=3KΩ and C=0.0068μF. Determine the pulse width.
4. What is the function of control input (pin5) of 555 timers?
5. List the applications of 555 timers in Monostable mode.
6. Why do we use negative trigger for Monostable operation?
7. Explain the trigger circuit used for Monostable multivibrator?
8. What are the applications of Monostable multivibrator?

Redraw circuit:

GRAPH

EXPERIMENT NO: 9 **Date:**

ASTABLE MULTIVIBRATOR USING 555 TIMER

AIM: To design an Astable Multivibrator using IC 555 timer to generate a square wave of 6.9 KHz with 52.38 % Duty Cycle.

APPARATUS:

1. C.R.O
2. Function generator
3. Regulated DC power Supply
4. CDS Board/ Bread Board.
5. Connecting patch chords.

COMPONENTS REQUIRED:

IC 555	1No
Resistor-------2.2kΩ	1No
3.3kΩ	1No
Capacitor-----0.1µf	1No
0.01µf	1No

CIRCUIT DIAGRAM:

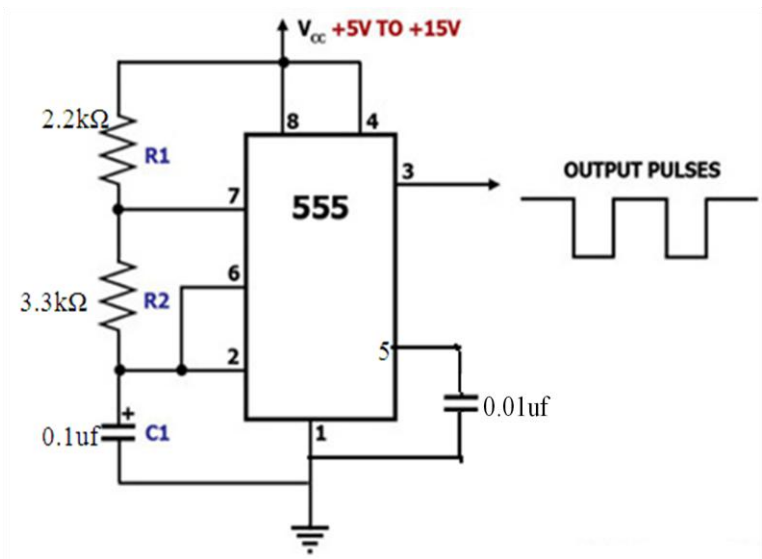

fig 9.1: circuit diagram for astable multivibrator

THEORY:

The 555 Timer is used in number of applications; it can be used as monostable, astable multivibrators, DC to DC converters, digital logic probes, analogy frequency meters, voltage regulators and time delay circuits. The IC 555 timer is 8-pin IC and it can operate in free-running (Astable) mode or in one-shot (Monostable) mode. The pin configuration of NE 555 Timer is as shown fig (1). It can produce accurate and highly stable time delays or oscillations.

Astable Multivibrator often called a free-running Multivibrator. External Trigger input is not required to operate the 555 as an Astable Configuration. However, the time during which the output is either high or low is determined by two external components Resistor & Capacitor. Fig shows the 555 as Astable Multivibrator. Initially, when the output is high, capacitor C starts charging towards Vcc through resistor Ra and Rb. As soon as voltage across the capacitor equals to 2/3 Vcc, comparator-1 triggers the flip-flop, and the output is low. Now capacitor discharges through Rb and transistor Q1. When the voltage across capacitor C equals to 1/3Vcc, comparator-2's output triggers the flip-flop, and the output goes high. Then the cycle repeats. The output voltage waveforms are as shown in fig (3).In this way capacitor periodically charges and discharges between 2/3Vcc and 1/3Vcc respectively.

The time during which the capacitor charges from 1/3Vcc to 2/3 Vcc is equal to the ON time of the timer (i.e. the output is HIGH) and is given by

$$tc = 0.69(R_1+R_2)C$$

The time during which the capacitor discharges from 2/3 Vcc to 1/3Vcc is equal to the OFF time of the timer, during which the output is LOW and is given by

$$td = 0.69(R_2)C$$

The total time period of the output is the sum of charging time(tc)and discharging time(td) and is given by

$$T = tc + td = 0.69(R_1 + 2R_2)\ C$$

Therefore the frequency of oscillations of Astable multivibrator is given by

$$F = 1/T = 1.45/\ (R_1 + 2R_2)\ C$$

DUTY CYCLE:

This term is in conjunction with Astable Multivibrator. The duty cycle is the ratio of the ON time, tc during which the output is high to the total time period T. It is generally expressed as a percentage.

Duty cycle, $D = (T_{ON} / T_{ON} + T_{OFF}) = tc / T = (R_1 + R_2) / (R_1 + 2R_2)$

DESIGN:

Step1: Choose C=0.01 μF

Step2: using the formula, $F = 1.45/\ (R_1 + 2R_2)\ C$, Get a relation between R_1 & R_2.

Step3: Consider the expression for duty cycle, $D= (T_{ON} / T_{ON} + T_{OFF}) = (R_1 + R_2) / (R_1 + 2R_2)$ & obtain a relation between R_1 & R_2.

Step4: Using the relations between R_1 & R_2., obtained in step2 & step3, solve for R_1 & R_2.

PROCEDURE:

1. Connect the IC 555 timer in Astable mode as shown in fig.
2. Connect the C.R.O at the output terminal (pin 3) and observe the output.
3. Record the waveforms at pin3, across the capacitor & compare them with the sample output waveforms as shown in fig (3)
4. Measure the charging time (tc), discharging time (td) and total time period/ Frequency from the output waveform.
5. Calculate tc, td, time period (T), frequency (f) of the square wave output and percentage duty cycle theoretically.
6. Compare the theoretical values charging time (tc), discharging time (td) total time period/ Frequency & % Duty cycle with the practical values.

OBSERVATION TABLE:

S.NO	Theoretical Values					Practical Values				
	t_c (m.sec)	t_d (m.sec)	T (m.sec)	f (in Hz)	D	t_c (m.sec)	t_d (m.sec)	T (m.sec)	F (inHz)	D

EXPECTED WAVEFORMS:

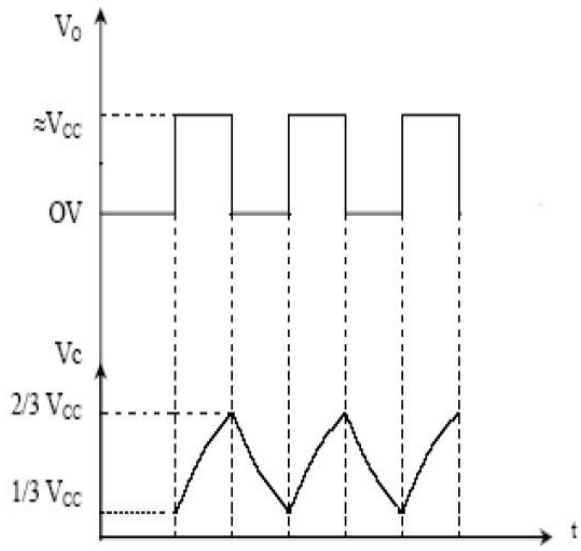

Fig 9.2: expected output waveforms of astable multivibrator

Observations:

Square wave Output signal

Amplitude = Time period =

Triangle wave Output signal

Amplitude = Time period =

Applications:

1. square wave generator
2. Voltage controlled oscillator
3. FSK(frequency shift keying) generator

RESULT: Hence designed & studied IC 555 timer as an Astable multivibrator and also calculated the frequency of oscillations & time period of output waveform.

REVIEW QUESTIONS:

1. List the important features of the IC555 Timer. 2. Define Duty cycle.
2. What are the modes of operation of Timer and explain the difference between two operating modes of the 555 Timer.
3. Consider the Astable multivibrator with R1=10KΩ,R2=200KΩ and C=0.1μF. Determine
   a) Frequency b) Duty cycle.
4. Design an Astable 555 timer circuit to produce a 2kHz square wave with a duty cycle of

70%.

5. What is the function of control input (pin5) of 555 timer?
6. Compare the time period 'T' of the Astable multivibrator using IC555 timer& op-amp IC741.
7. Why do we connect pin 4 of IC 555 timer to supply pin when it is not used.
8. List out the applications of astble multivibrator.

Redraw Circuit:

GRAPH

EXPERIMENT NO: 10 **Date:**

Schmitt Trigger Circuits – using IC 741 and IC 555

AIM: To construct and study the Schmitt Trigger using IC741 and IC 555 Operational Amplifiers

APPARATUS REQUIRED:

1. Function Generator
2. Regulated DC power Supply
3. Dual Channel Oscilloscope(CRO)
4. Digital Multimeter
5. CDS Board / Bread Board
6. Connecting wires

COMPONENTS REQUIRED:

IC 555	1No
Resistor-------10kΩ	1No
1kΩ	2No
100kΩ	2No
Capacitor-----0.1µf	1No
0.01µf	1No

CIRCUIT DIAGRAMS:

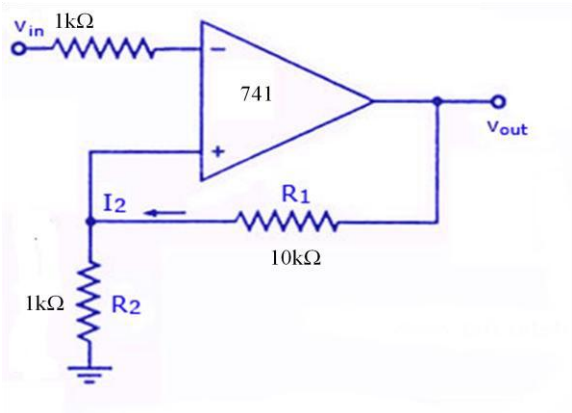

Fig 10.1: circuit diagram of schmitt trigger using IC 741

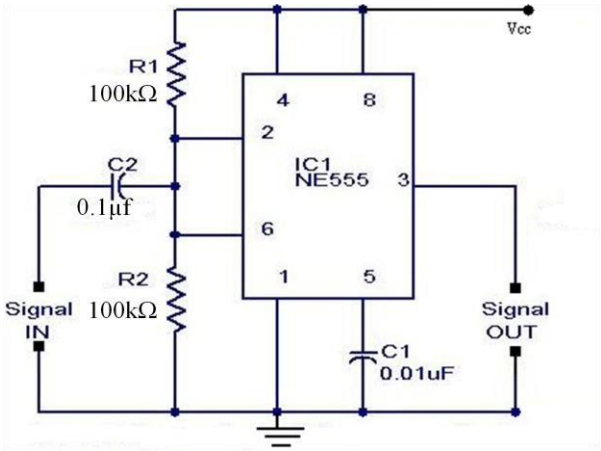

Fig 10.2: circuit diagram of schmitt trigger using IC 555

THEORY:

In Schmitt Trigger two internal comparators are tied together and externally biased at VCC/2 through R_1 & R_2. Since the upper comparator will trip at (2/3) VCC and lower comparator at (2/3) VCC the bias provided by R1 & R2 is centered within these two thresholds. Thus a sine wave of sufficient amplitude (>VCC/6 = 2/3 VCC – VCC/2) to exceed the reference levels causes the internal flip –flop to alternately set and reset providing a square wave output.

PROCEDURE for IC 741

1. Connect the circuit as shown Fig.
2. Set Function Generator output for sine wave signal of Amplitude at 1V(p-p) & frequency 1KHz.
3. Set R1 and R2 values at fixed positions and note down the values in tabular column. Calculate theoretical values of Vut and Vlt and note down the values in tabular column. (+Vsat = 14V,- Vsat = -14V).
4. Apply Function Generator output at input terminals Vi, connect C.R.O- CH2 at output terminals Vo, C.R.O-CH1 at input terminals Vi.
5. Observe square wave output on C.R.O for the given input sine wave & compare them with the sample waveform as shown in fig.2.
6. Note down the practical V_{ut} , V_{lt} and VH values in tabular column.
7. Compare the theoretical and practical values of Vut,V_{lt} and V_H

PROCEDURE for IC 555:

1. Connect the circuit as shown in fig (10.2).
2. Apply the input sine wave 5V (P-P) using function generator at 1KHZ frequency.
3. Observe the output waveform at Pin No: 3.

INPUT AND OUTPUT WAVE FORMS OF SCHMITTH TRIGGER:

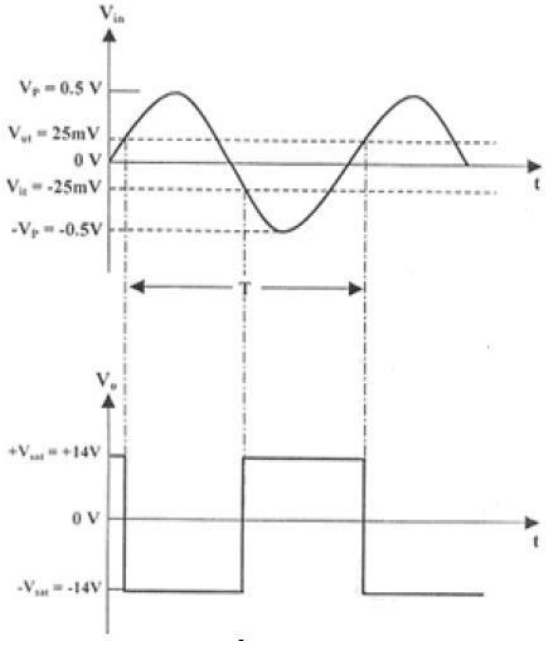

Fig 10.3: expected input and output waveforms of Schmitt trigger

<u>Observations for Schmitt trigger using IC 741:</u>

Input signal

Amplitude = Time period =

Output signal

Amplitude = Time period =

<u>Observations for Schmitt trigger using IC 555:</u>

Input signal

Amplitude = Time period =

Output signal

Amplitude = Time period =

Applications:

1. on/off controllers
2. Used as a comparator

RESULT: Hence constructed and studied Schmitt trigger using IC 741 and IC 555

REVIEW QUESTIONS:

1. How can a comparator be converted to Schmitt trigger
2. What do you mean by the Phenomenon hysteresis or backlash?
3. Why do we short pin 2 and pin 6 of IC 555 timer for Schmitt trigger operation.
4. Why do we connect pin 4 of 555 timer to Vcc.
5. Why do we call Schmitt trigger as square wave generator.
6. How do you vary the duty cycle of the output waveform?
7. What are the applications of Schmitt trigger?
8. Design a Schmitt trigger with an UTP =3V and LTP=5V and an input voltage of 10v.

Redraw Circuit:

GRAPH

GRAPH

EXPERIMENT NO: 11 **Date:**

PHASE LOCKED LOOP (PLL) USING IC 565

AIM: To calculate free running frequency, capture range and lock range of PLL System.

APPARATUS REQUIRED:

1. C.R.O
2. Function Generator
3. DC power supply
4. CDS board / Bread Board
5. Connecting wires

COMPONENTS REQUIRED:

1.	LM 565 IC		: 1No
2.	Resistors	10K	: 1No
		680Ω	: 2No
3.	Capacitors	0.1μ F	: 1No
		1μ F	: 1No
		0.01μ F	: 1No

CIRCUIT DIAGRAM:

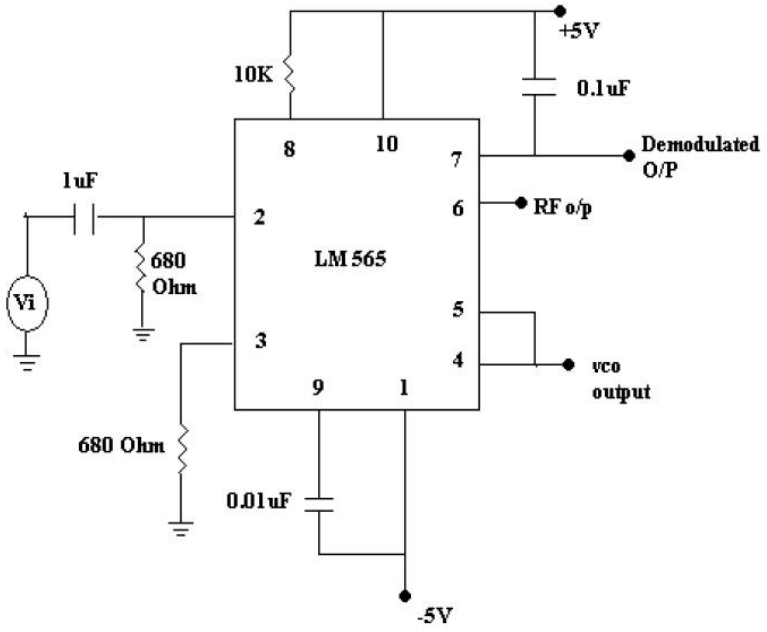

Fig 11.1:circuit diagram of PLL using IC 565

THEORY:

The fig.11.1 shows the phase-locked loop (PLL) in its basic form. The PLL consists of i) a phase detector ii) a low pass filter and iii) a voltage controlled oscillator as shown.

The phase detector, or comparator compares the input frequency f_{IN} with the feedback frequency f_{OUT}. The output of the phase detector is proportional to the phase difference between f_{IN} and fout. The output voltage of a phase detector is a dc voltage and therefore is often referred to as the error voltage. The output of the phase detector is then applied to the low-pass filter, which removes the high-frequency noise and produces a dc level. This dc level, in turn, is the input to the voltage-controlled oscillator (VCO). The filter also helps in establishing the dynamic characteristics of the PLL circuit. The output frequency of the VCO is directly proportional to the input dc level. The VCO frequency is compared with the input frequencies and adjusted until it is equal to the input frequencies. In short, the phase-locked loop goes through three states: free running, capture, and phase lock.

Before the input is applied, the phase-locked loop is in the free-running state. Once the input frequency is applied, the VCO frequency starts to change and the phase-locked loop is said to be in the capture mode. The VCO frequency continues to change until it equals the input frequency, and the phase-locked state. When phase locked, the loop tracks any change in the input frequency through its repetitive action.

Lock Range: The range of frequencies over which the PLL can maintain lock with incoming signal is called the " Lock Range" or "Track Range"

FL= 8f0/V where V= + V –(–V), where f0 is free running frequency. Capture range: The range of frequencies over which the PLL can acquire lock with an input signal is called the capture range.

PROCEDURE:

1. Apply +5v to pin 10 and –5v to pin 1 of LM565
2. Connect R1= 10KΩ resistor from pin 8 to10 and C1 =0.01μ F capacitor from pin 9 to 1.
3. Connect 680Ω resistor from pin 2 & pin 3 to ground.
4. Connect pin 4(VCO o/p) to CRO and measure its frequency. This frequency is called the free running frequency, fo.
5. Calculate f0 theoretically using the formula f0 = 1.2 /4R1C1 and compare it with practical value.
6. Connect the circuit as shown in fig.
7. Apply square wave at the input with amplitude of 2Vpp and also connect it to channel 1 of CRO.
8. Connect pin 4(VCO o/p) to channel 2 of CRO.
9. Vary the input signal frequency in steps and measure its corresponding o/p frequency.
10. Find the lock range and capture range from the obtained data.

TABULAR COLUMN:

S.No	Input frequency in HZ	Output frequency in HZ	F_c in HZ	F_L in HZ

Applications:
1. Frequency multiplier
2. Frequency synthesizer
3. FM demodulator
4. FSK demodulator
5. AM detection
6. Frequency translation

RESULT: Free running frequency, lock range and capture range of PLL are measured practically and compared with theoretical values.

REVIEW QUESTIONS:
1. Define lock range
2. Define capture range
3. What is the basic operating frequency of VCO
4. What is meant by phase detector
5. What are the types of phase detector
6. Calculate lock range and capture range with basic operating frequency of 2khz and a cut of frequency of 1khz

Redraw Circuit:

EXPERIMENT NO: 12 **Date:**

VOLTAGE CONTROLLED OSCILLATOR (IC 566)

AIM: To construct and study the voltage controlled oscillator-using IC 566.

APPARATUS REQUIRED:

1. Function Generator.
2. C.R.O.
3. CDS Board/ Bread Board
4. Connecting Patch chords.

COMPONENTS REQUIRED:

IC 566		1No
Resistor	10kΩ	1No
	1.5kΩ	1No
	20kΩ	1No
Capacitor	1µf	1No
	0.1µf	1No
	0.01µf	1No

CIRCUIT DIAGRAM:

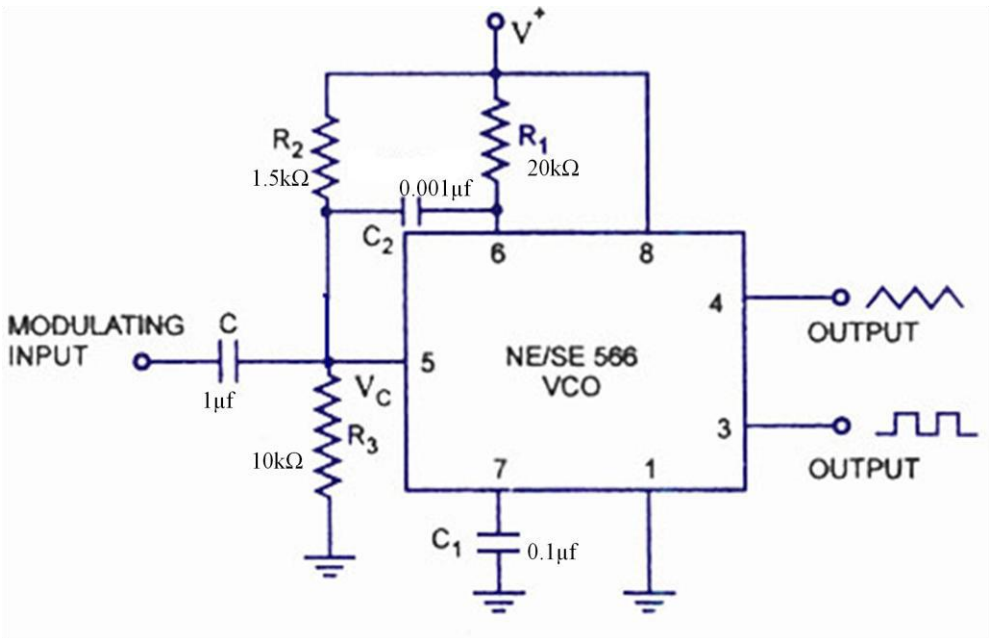

Fig 12.1: circuit diagram of VCO using IC 566

THOERY:

Fig.12.1 shows the circuit diagram of VCO. This arrangement R1C1 combination determines the free running frequency and the control voltage Vc at terminal 5 is sent by the voltage divider formed with R2 and R3. The initial voltage Vc at terminal is

$\frac{3}{4} V_{cc} \leq V_c \leq V_{cc}$ Where +V is the total supply voltage.

PROCEDURE:

1. Connect the circuit as shown in fig.
2. Switch on the power supply of 12V DC & observe square wave output at pin no.3 & triangular wave output at pin no.4.
3. Keep the product of R1 C1 as constant.
4. By varying the control voltage Vc, between ¾(Vcc) and Vcc observe the output frequency.

WAVEFORMS:

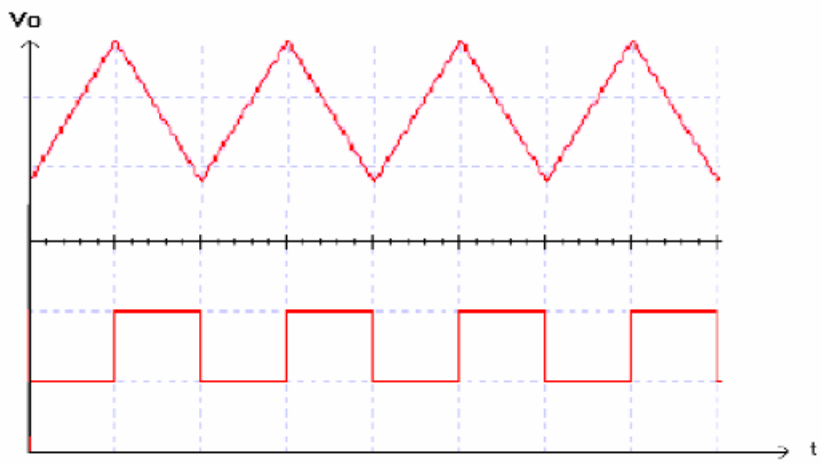

Fig 12.2: expected output waveforms of VCO

Observations:

Square wave Output signal

Amplitude = Time period =

Triangle wave Output signal

Amplitude = Time period =

Applications:

1. Function generators,
2. The production of electronic music, to generate variable tones,
3. Phase-locked loops,
4. Frequency synthesizers used in communication equipment.

RESULT: Voltage controlled oscillator-using IC 566 is constructed and the frequency of oscillations is estimated. Also observed the variations in the output signal frequency in accordance with the modulating or control voltage, Vc.

REVIEW QUESTIONS:

1. Mention the applications of voltage-controlled oscillator.
2. How do you vary the VCO frequency?
3. Why it is called as Voltage controlled oscillator.
4. Draw the internal block diagram of IC 566 and explain.
5. Derive f0 of the voltage-controlled oscillator.
6. What is the voltage to frequency conversion factor Kv of IC 566?
7. Give the pin configuration of IC 566 and explain each pin.
8. list out the applications of VCO.

Redraw Circuit:

GRAPH

EXPERIMENT NO: 13 **Date:**

VOLTAGE REGULATOR USING IC 723

AIM: a) To construct and study low and high voltage regulators using IC 723. b) To find the %regulation of low and high voltage regulators.

APPARATUS REQUIRED:

1. Oscilloscope.
2. Digital Multimeter.
3. Connecting patch chords.
4. CDS Board / Bread Board
5. Regulated Power Supply

COMPONENTS REQUIRED:

1.	IC 723	: 1No.
3.	Resistors ---- 2.2KΩ	: 2No.
	3.3kΩ,30kΩ,330kΩ	: 1No.
4.	Capacitors ---- 100 pF	: 1No.
	0.1 µF	: 1No.

CIRCUIT DIAGRAMS:

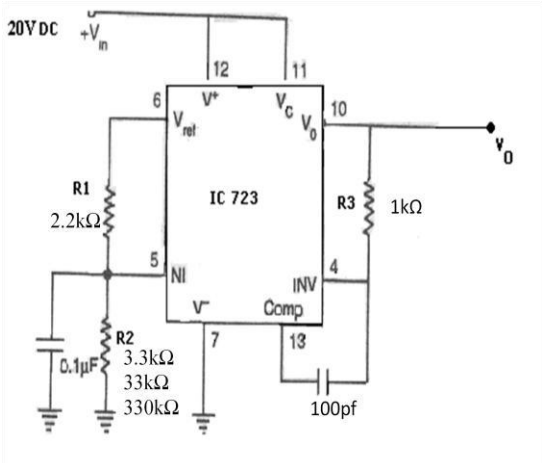

Fig 13.1:circuit diagram oflow voltage regulator

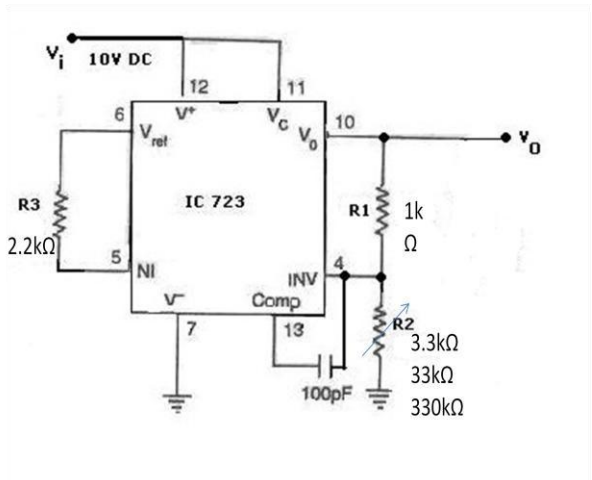

Fig 13.2:circuit diagram of high voltage regulator

Theory:

The IC 723 is a monolithic integrated circuit voltage regulator featuring high ripple rejection, excellent input and load regulation & excellent temperature stability etc. It consists of a temperature compensating reference voltage amplifier, an error amplifier, 150mA output transistor and an adjustable output current limiter.

The basic low voltage regulator type 723 circuit is shown in figure.1.The unregulated input voltage is 24V and the regulated output voltage is varied from 0.2V to 7.5V by varyingthe value of

R2. A stabilizing capacitor (C1) of 100pF is connected between frequency compensation terminal and inverting (INV) terminal. External NPN pass transistor is added to the basic 723-regulator circuit to increase its load current capability. For intermediate output voltages the following formula can be used

$$Vout = (R_2/R_1+R_2)\ Vref$$

The basic high voltage regulator type 723 circuit is shown in figure.2.The output voltage can be regulated from 7 to 37Volts for an input voltage range from 9.5 to 40Volts.

PROCEDURE:

LOW VOLTAGE REGULATOR

1. Connect the circuit diagram as shown in figure.13.1.
2. Apply the unregulated voltage to the 723 IC and note down the regulator output voltage.
3. Calculate the line regulation of the regulator using the formula

$$\text{Line Regulation} = \Delta V_O / \Delta V_i$$

4. By varying 10K potentiometer at the load section and note down the regulator output voltage.
5. Calculate the Load regulation of the regulator using the formula

$$\text{Load Regulation} == \Delta V_O / \Delta I_L$$

6. Also calculate the Percentage of load regulation using the formula

$$\frac{E_1 - E_2}{E_1} * 100$$

7. Where E_1 = Output voltage without load & E_2 = Output voltage with load.

HIGH VOLTAGE REGULATOR

1. Connect the circuit diagram as shown in figure 13.2
2. Apply the unregulated voltage to the 723 IC and note down the regulator output voltage.
3. Calculate the line regulation of the regulator using the formula

$$\text{Line Regulation} = \Delta V_O / \Delta V_i$$

5. By varying 10K potentiometer at the load section and note down the regulator output Voltage.
6. Calculate the Load regulation of the regulator using the formula

$$\text{Load Regulation} = \Delta V_O / \Delta I_L$$

6. Also calculate the Percentage of load regulation using the formula

$$\frac{E_1 - E_2}{E_1} * 100$$

7. Where E1 = Output voltage without load & E2 = Output voltage with load.

OBSERVATION TABLE:

i) FOR LOW VOLTAGE REGULATOR

LINE REGULATION: (R_L is constant)

S.No	Unregulated DC input, V_i in volts	regulated DC input, V_o in volts		
		3.3kΩ	33kΩ	330kΩ

LOAD REGULATION: (Vi is Constant)

S.No	Load resistance, R_L in Ohms	regulated DC input, V_o in volts		

OBSERVATION TABLE:

i) FOR HIGH VOLTAGE REGULATOR

LINE REGULATION: (R_L is constant)

S.No	Unregulated DC input, V_i in volts	regulated DC input, V_o in volts		
		3.3kΩ	33kΩ	330kΩ

LOAD REGULATION: (Vi is Constant)

S.No	Load resistance,R_L in Ohms	regulated DC input,V_o in volts		

EXPECTED WAVE FORMS

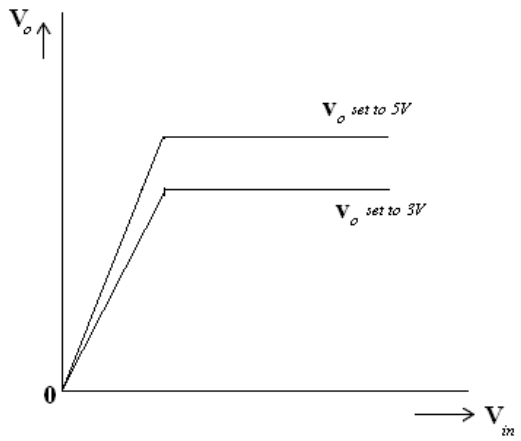

Fig 13.3:expected line regulation waveform

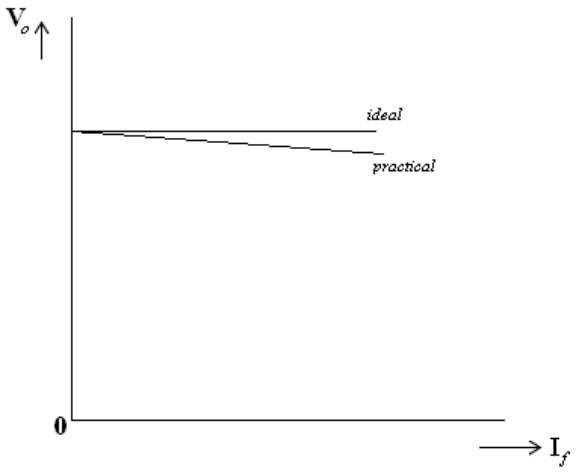

Fig 13.4:expected load regulation waveform

Applications:

1. Low current consumption
2. Overvoltage/ Short-circuit protection
3. Reverse polarity protection
4. Over temperature protection
5. Load protection

RESULT: Low and high voltage regulators using IC 723 were constructed and studied. Also the line and load regulations of the low & high voltage regulators are verified.

REVIEW QUESTIONS:

1. What is the function of a voltage regulator?
2. What is a voltage reference? Why is it needed?
3. Draw the functional block diagram of 723 regulators and explain.
4. Design a high voltage and low voltage regulator using IC 723.
5. Define line and load regulation of a regulator.
6. List the features of a voltage regulator IC 723.
7. List the different types of IC voltage regulators.
8. What are the applications of voltage regulator?

Redraw Circuit:

GRAPH

GRAPH

EXPERIMENT NO: 14 **Date:**

THREE TERMINAL VOLTAGE REGULATORS

AIM: a) To construct and study the 3-terminal fixed voltage regulator using IC 78XX and 79XX series.
b) To find line regulation and load regulation of the IC regulator.

APPARATUS REQUIRED:

1. Multimeter
2. Regulated DC Dual Power supply
3. CDS Board / Bread Board
4. Connecting patch Chords

COMPONENTS REQUIRED:

IC's

7805	:1No
7812	:1No
7809	:1No

CIRCUIT DIAGRAM:

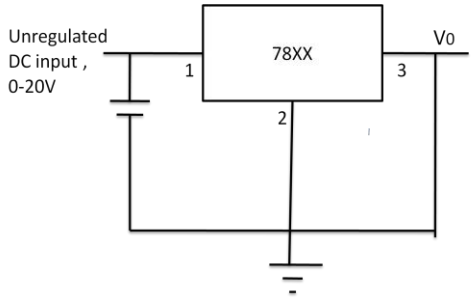

Fig 14.1circuit diagram of Fixed Positive Voltage regulator

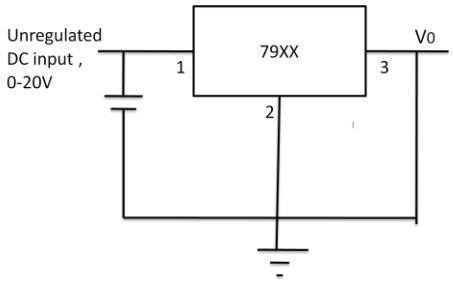

Fig 14.2circuit diagram of Fixed negative Voltage regulator

PROCEDURE:

For fixed positive voltage regulator (78XX):

1. Connect the circuit diagram as shown in figure.14.1
2. Apply the unregulated voltage to the IC 78XX and note down the regulator output voltage, vary input voltage from 7V to 20V and record the output voltages
3. Calculate the line regulation of the regulator using the formula

$$\text{Line Regulation} = \Delta V_O / \Delta V_i$$

5. By varying the load resistance **RL** note down the regulator output voltage.
6. Calculate the Load regulation of the regulator using the formula

$$\text{Load Regulation} == \Delta V_O / \Delta I_L$$

For fixed negative voltage regulator (79XX):

1. Connect the circuit diagram as shown in figure.2.
2. Apply the unregulated voltage to the IC 79XX and note down the regulator output voltage, vary input voltage from 7V to 20V and record the output voltages
3. Calculate the line regulation of the regulator using the formula

$$\text{Line Regulation} = \Delta V_O / \Delta V_i$$

4. By varying the load resistance **RL** note down the regulator output voltage.

5. Calculate the Load regulation of the regulator using the formula

$$\text{Load Regulation} == \Delta V_O / \Delta I_L$$

OBSERVATION TABLES:
FOR POSITIVE VOLTAGE REGULATOR
LINE REGULATION: **(RL is constant)**

S.No	Unregulated DC input, V_i in volts	regulated DC input, V_o in volts		
		5V	9V	12V

EXPECTED WAVE FORMS:

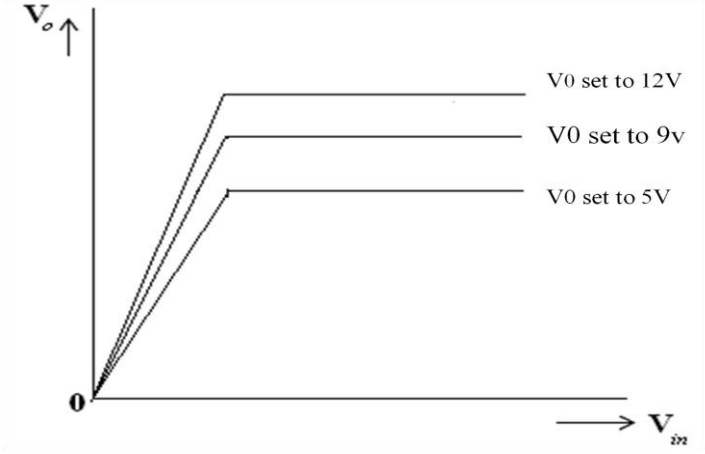

Fig 14.3:expected output waveforms Line regulation for 78xx

RESULT: Hence constructed and studied the 3-terminal fixed voltage regulator using IC 78XX and 79XX series & also the line regulation and load regulation of them are verified.

REVIEW QUESTIONS:

1. Define line and load regulation.
2. Mention the application of voltage regulator.
3. List the types of voltage regulator.
4. List the different types of 3- terminal voltage regulator IC's?
5. Draw and explain the internal block diagram of 3- terminal regulator IC.
6. What is the difference between a +ve and a –ve voltage regulator.
7. Compare three terminal voltage regulators with 723 voltage regulator.
8. List the features of IC voltage regulators.

Redraw Circuit:

GRAPH

EXPERIMENT NO: 15 **Date:**

DIGITAL TO ANALOG (D/A) CONVERTERS

AIM: To obtain analog output voltages for the digital input data using 4-bit R-2R ladder type D/A converter.

APPARATUS REQUIRED:

1. 4 – Bit D/A converter (R-2R) Trainer Kit.
2. Multimeter.

COMPONENTS REQUIRED:

IC 741		1No
Resistor	10kΩ	3No
	22kΩ	6No

CIRCUIT DIAGRAM:

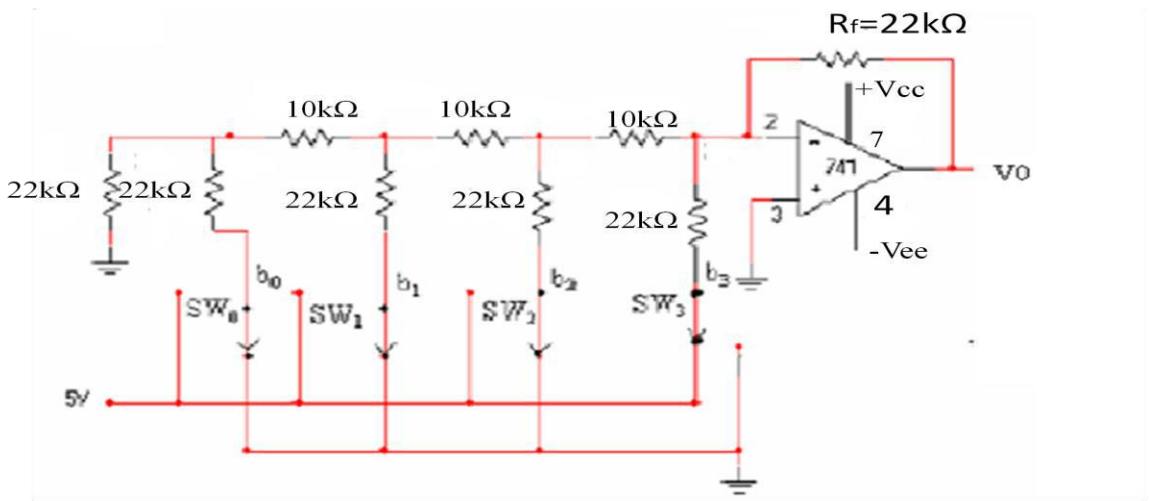

Fig 15.1: circuit diagram of D/A converter

PROCEDURE:

1. Connect the trainer to the mains and switch on the power supply.
2. Measure the supply voltages of the circuit as +12V & -12V.
3. Calculate theoretically Vo for all digital Input data using formula.

$$V_o = -R_f\left(\frac{b_0}{R} + \frac{2b_1}{R} + \frac{4b_2}{R} + \frac{8b_3}{R}\right)$$

4. In this experiment Rf = 22kΩ & R= 10kΩ.
5. Note down Output voltages for different combinations of digital inputs and compare it with theoretical values.

OBSERVATION TABLE:

Digital Input Data				Theoretical Value of the output, V_o (in volts)	Practical Value of the output, V_o (in volts)
b1	b2	b3	b4		
0	0	0	0		
0	0	0	1		
0	0	1	0		
0	0	1	1		
0	1	0	0		
0	1	0	1		
0	1	1	0		
0	1	1	1		
1	0	0	0		
1	0	0	1		
1	0	1	0		
1	0	1	1		
1	1	0	0		
1	1	0	1		
1	1	1	0		
1	1	1	1		

Model graph:

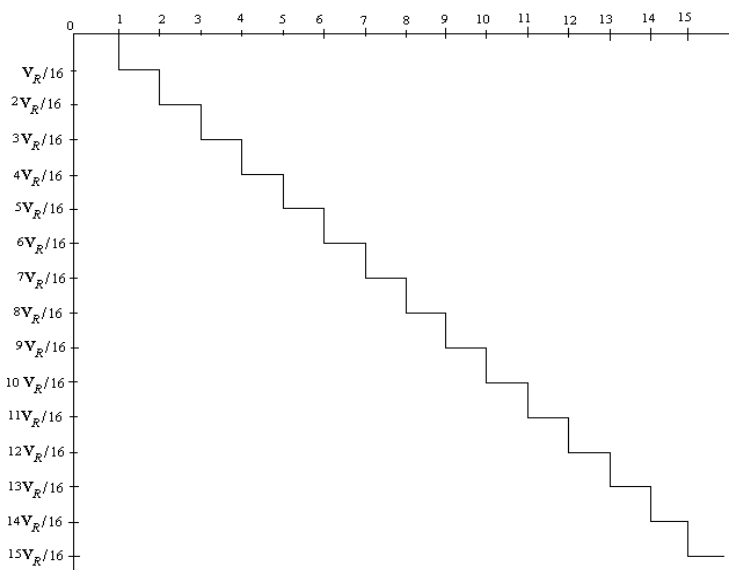

Applications:

1. Audio

   Most modern audio signals are stored in digital form (for example MP3s and CDs) and in Order to be heard through speakers they must be converted into an analog signal.

2. Video

   Video signals from a digital source, such as a computer, must be converted to analog form If they are to be displayed on an analog monitor.

RESULT: Obtained analog output voltages for the given digital input data using 4- bit R-2R ladder network D/A converter.

REVIEW QUESTIONS:

1. Derive the expression for the output voltage V0 of R-2R type D/A converter.
2. What are the advantages of R-2R type D/A converter?
3. Compare R-2R Type with weighted resistor type D/A converter.
4. Mention the applications of D/A converters.
5. Define the terms full-scale voltage and one least-significant bit for D/A converter.
6. Determine the output voltage for the following input digital words when 4-bit D/A converter with Vr=10V,Rf=10KΩ is considered
   i) 0001 ii) 0110 iii) 1010
7. What is the difference between Inverted R-2R and Non-Inverted R-2R type D/A converter?
8. What are the applications of D/A converter?

Redraw Circuit:

GRAPH

Projects to be implemented:

1. Automatic Street Light

Introduction:

Needs no manual operation for switching ON and OFF. When there is a need of light it automatically switches ON. When darkness rises to a certain level then sensor circuit gets activated and switches ON and when there is other source of light i.e. daytime, the street light gets OFF. The sensitiveness of the street light can also be adjusted. In our project we have used four L.E.D as a symbol of street lamp, but for high power switching one can connect Relay (electromagnetic switch) at the output of pin 3 of I.C 555 that will make easy to turn ON/OFF any electrical appliances that are connected through relay.

Principle:

This circuit uses a popular timer I.C 555. I.C 555 is connected as comparator with pin-6 connected with positive rail, the output goes high(1) when the trigger pin 2 is at lower then 1/3rd level of the supply voltage. Conversely the output goes low (0) when it is above 1/3rd level. So small change in the voltage of pin-2 is enough to change the level of output (pin-3) from 1 to 0 and 0 to 1. The output has only two states high and low and can not remain in any intermediate stage. It is powered by a 6V battery for portable use. The circuit is economic in power consumption. Pin 4, 6 and 8 is connected to the positive supply and pin 1 is grounded. To detect the present of an object we have used LDR and a source of light.

LDR is a special type of resistance whose value depends on the brightness of the light which is falling on it. It has resistance of about 1 mega ohm when in total darkness, but a resistance of only about 5k ohms when brightness illuminated. It responds to a large part of light spectrum. We have made a potential divider circuit with LDR and 100K variable resistance connected in series. We know that voltage is directly proportional to conductance so more voltage we will get from this divider when LDR is getting light and low voltage in darkness. This divided voltage is given to pin 2 of IC 555. Variable resistance is so adjusted that it crosses potential of 1/3rd in brightness and fall below 1/3rd in darkness. Sensitiveness can be adjusted by this variable resistance. As soon as LDR gets dark the voltage of pin 2 drops 1/3rd of the supply voltage and pin 3 gets high and LED or buzzer which is connected to the output gets activated.

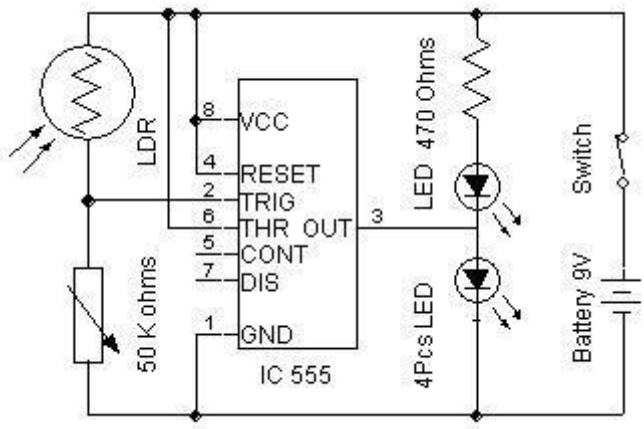

Circuit Diagram of Automatic Street Light

Component used :

1. 9v Battery with strip
2. Switch
3. L.D.R (Light Depending Resistance)
4. I.C NE555 with Base
5. L.E.D (Light Emitting Diode) 3 to 6 pieces.
6. Variable Resistance of 47 KΩ
7. P.C.B (Printed Circuit Board of 555 or Vero board.

2.Temperature Sensor

This project uses IC LM35 as a sensor for detecting accurate centigrade temperature. Linearity defines how well over a range of temperature a sensor's output consistently changes. Unlike thermistor, Linearity of a precision IC Sensors are very good of 0.5°C accuracy and has wide temperature range. its output voltage is linearly proportional to the Celsius (Centigrade) temperature.
The LM35 is rated to operate over a -55° to +150°C temperature range.It draws only 60 µA from its supply, it has very low self-heating, less than 0.1°C in still air. LM35 Operates from 4 to 30 volts.

Output of IC is 10mv/degree centigrade for eg if the output of sensor is 280 mV then temperature is 28 degree C. so by using a Digital multimeter we can easily calculate the degree temperature. For trigger point you should set the voltage of pin 2 of IC 741 by using preset or potentiometer. Our aim of this project is not to construct a thermometer but to activate or deactivate a device at a particular margin temperature. For simplicity we have used 2 LED for indication of both low (Green) and high (Red) temperature.

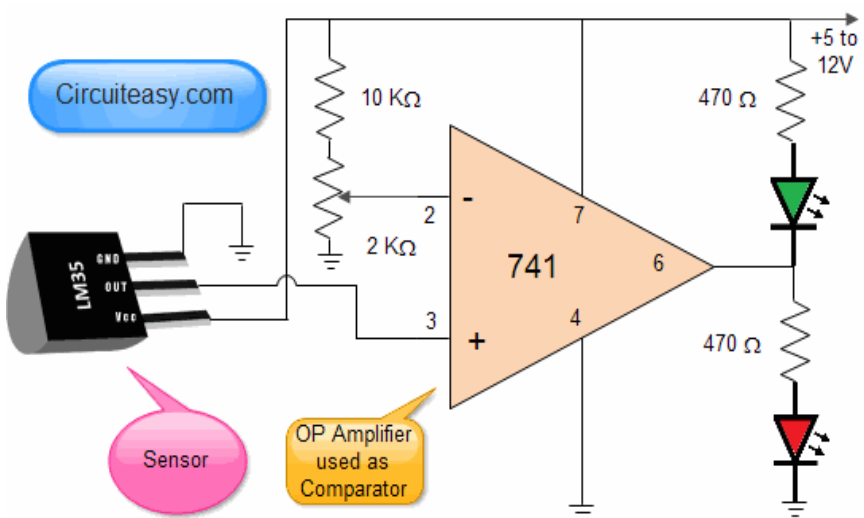

Circuit Diagram of temperature sensor

Working: The output of IC2 increases in proportion to the temperature by 10 mV per degree. This varying voltage is feed to a comparator IC 741 (OP Amplifier). OP Amplifier are among the most widely used electronic devices today.The op-amp is one type of differential amplifier. It has two input inverting (-) and non-inverting (+) and one output pin. We have used IC741 as non-inverting amplifier which means pin 3 is the input and the output is not reversed. This circuit amplifies the difference between its input terminals.
As a comparator, Bistable output of an op amplifier is as follows :-

$$V_{\mathbf{out}} = \begin{cases} V_{\mathrm{S}+} & \text{if } V_1 > V_2, \\ V_{\mathrm{S}-} & \text{if } V_1 < V_2, \\ 0 & \text{if } V_1 = V_2, \end{cases}$$

Partlist:
ICLM35,ICLM741
Resistance:10KOhms,470Ohms-2Pcs
Preset or P.O.T of 2KOhms
LED-2pcs(RedandGreen)
9VBatterywithSnapSwitch, wire
By making this Temperature Sensor Project, student will be capable of making many similar project i.e Automatic room heater controller, determine hotness of Tea or Coffee to avoid burning your tongue, Automatic Fan Controller etc.
You may also be Interested in our experiment: Making a Digital Thermometer.

3.Electronic Eye

Electronic eye has much use in this electronic age, also Known as magic eye. It can be used as an automatic guest indicator at the door, if fitted on the bottom of the door entrance. Once it is installed at the door there is no need to install a call bell. It can also be used at homes or in banks as a burglar alarm. Fix the LDR to the wooden door or a locker to be protected in such a manner that when anybody tries to open it, a shadow falls on the LDR and the circuit gets activated and produce a pleasant sound through the buzzer. This electronic eye circuit uses NOT gate from CMOS I.C CD 4049. CD 4049 contains six independent NOT gate in one package; we have used one only. NOT gate output goes high(1) when the input pin 3 is at lower then 1/3rd level of the supply voltage, conversely the output goes low (0) when it is above 1/3rd level. So small change in the voltage of pin-2 is enough to change the level of output (pin-3) from 1 to 0 and 0 to 1. The output has only two states high and low and can not remain in any intermediate stage. It is powered by a 9V battery for portable use. The circuit is economical in power consumption. Pin 1 is connected to the positive supply and pin 8 is grounded. To detect the present of an object we have used LDR and a source of light. LDR is a special type of resistance whose value depends on the brightness of the light that is falling on it. It has resistance of about 1 mega ohm when in total darkness, but a resistance of only about 5k ohms when brightness illuminated. It responds to a large part of light spectrum.We have made a potential divider circuit with LDR and 220 KΩ resistance connected in series. We know that voltage is directly proportional to conductance so more voltage we will get from this divider when LDR is getting light and low voltage in darkness. This divided voltage is given to input of NOT gate.As soon as LDR gets dark the voltage of input not gate drops 1/3rd of the supply voltage and pin 2 gets high and LED or buzzer which is connected to the output gets activated. Advantage of using Logic gate is that data can be easily send to other digital interface device ie one can easily fed data to computer using parallel port or for further processing .

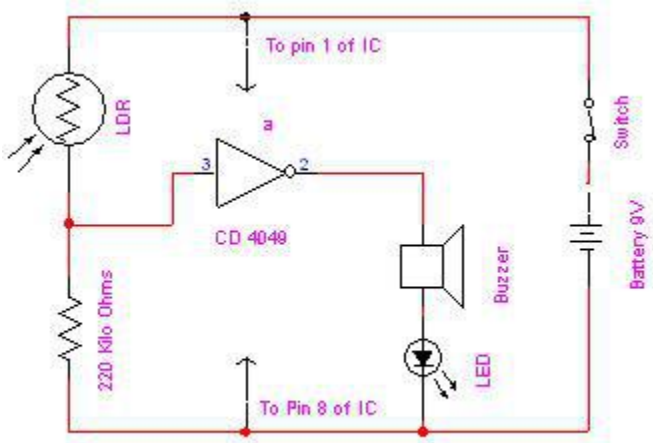

Circuit Diagram of Electronic Eye

4.PWM Based DC Fan Controller:

We use DC fans in many systems in our day to day life. For example, CPU fans, fume extinguishers and many more appliances which we make use of are operated by DC. Most of the times we will have a need to adjust the speed of the motors to our requirement. Although some systems have an automatic adjustment system for fan speed, not all systems possess this functionality. So, we will have to adjust the speed of our fan ourselves occasionally.To adjust the speed of our fan manually, there are multiple ways to do that. We can adjust the speed by using a resistance in series with the motor. This is the simplest of all ways but it is not usually preferred because if we want to use any devices like microcontrollers or any other digital equipment for automating our DC fan speed, then this method will not work in general. A more efficient way to proceed is by using pulse width modulation technique to manage the speed of our DC motor.

Circuit Diagram of PWM Based DC Fan Controller:

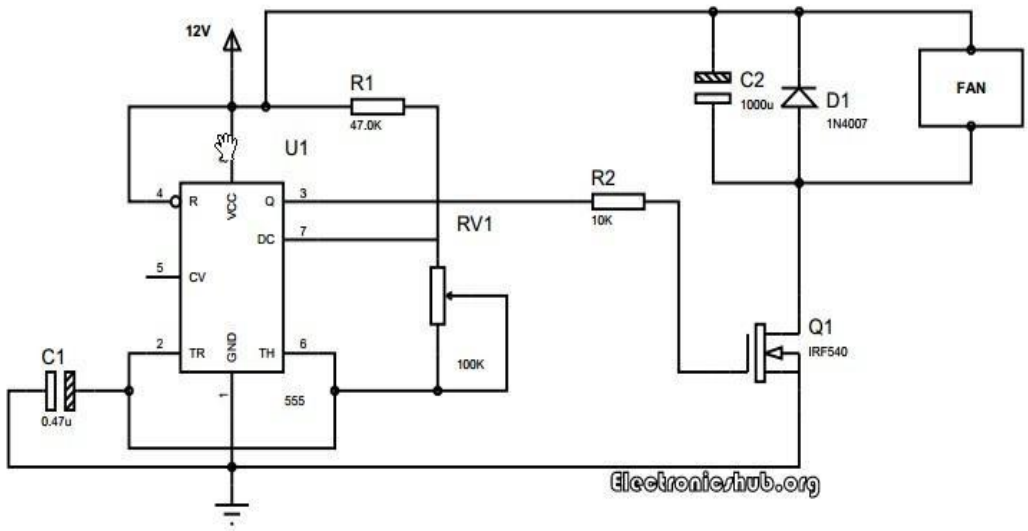

In this circuit, the DC motor is operated by a 555 integrated circuit. The IC 555 in this circuit is being operated in astable mode. In this mode, the circuit can be used as a pulse width modulator with a few small adjustments to the circuit. The frequency of operation of the circuit is provided by the passive parameters of resistances and capacitances attached to it. The resistance between pin-7 and pin-8, the resistance between pin-6 and pin-7 and the capacitance between pin-2 and the ground govern the frequency of operation and duty cycle of the ic 555 in astable mode. The duty cycle is governed by the resistor which is in between pin-6 and pin-7 of the IC 555 timer. So, by

taking advantage of the circuits working, we can change the 555 astable multivibrator into a pulse width modulator by using a variable resistor instead of a constant resistor in between pin-6 and pin-7.One of the best things about this circuit is that we can make it work as an astable multivibrator with little hardware and by little cost which can save both the cost involved in making it as well as the space on the printed circuit board is saved. if we want a sophisticated pulse width modulator which works more accurately and which can have more adjusting capabilities, then it is better to use a microcontroller based pulse width modulator than the one which we are using now. However, the circuit or the application for which we are using a pulse width modulator is not so sensitive and hence does not demand so much of accuracy. In such a case, the circuit which we are using with a bare IC 555 is better as it saves our monetary as well as space resources in building the circuit.The duty cycle of the circuit can be changed by changing the resistance between pin-7 and pin-6. If we increase the duty cycle, the speed of the motor increases and if we decrease the duty cycle, the speed of the motor decreases.

5.Automatic Washroom Light Switch

We turn On the lights in our washroom when we enter it and turn them off when we leave. We sometimes forget to turn Off the lights after leaving the washroom. This may lead to power wastage and also the lifetime of the lights may decrease. To avoid these problems, we are going to make a circuit which automatically turns On the lights when a person enters the washroom and it automatically turns it Off when he leaves it.By automating this, there are many advantages like, the person need not care to turn On the light always when he is using the washroom. The circuit which we are doing does it automatically for that person. Also, the person need not turn it off after using the washroom. There is no fear that he forgets to turn it Off. The circuit is also designed to consume lesser power so that the circuit can be used in any household or public washrooms without worrying about the power bills.

Automatic Washroom Light Switch Circuit Diagram:

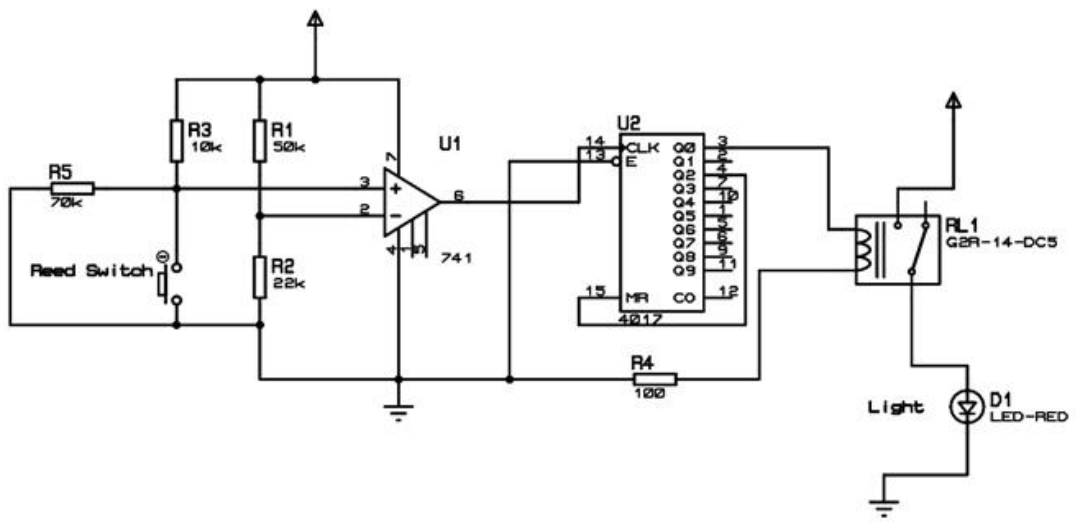

The operation of the circuit is as follows. When the door of the washroom is opened and closed, the circuit turns switches On the light using a relay. When the door opens and closes for the second time, the circuit turns Off the light by turning off the relay.The element which is used to detect the opening and closing of the door is a reed switch. There are two types of reed switches. We are using the one which will be closed in normal state and open when there is a magnetic field nearby. A reed switch electrically is just a relay kind of component but unlike a relay which activates when a coil voltage is supplied, the reed switch activates when a magnetic field is detected in the vicinity. The circuit is given a power supply of 9V. The pin-16 of IC 4017 is given 9V. The pin-8 of 4017 is given to ground.The circuit uses IC 741 op-amp as a comparator arranged such that its output is high by default when the door is closed. The circuit is attached to the door frame whereas

a permanent magnet is attached to the door in such a way that it comes closer to the reed switch when it is closed. The IC 4017 is made to alternate between each door open and door close. When the door is opened and closed for one time, the circuit turns On the relay and the the Light turns ON. When the door is opened and closed for the next time, the circuit turns Off the relay and the light turns off. The IC 4017 is capable of counting upto nine counts but we are restricting it to count only two and reset back. The ability of this IC to adjust the count value as desired helped us in this project to use it as a one bit counter.When the door is closed, the reed switch opens and hence the op-amp output which is the 6th pin of IC 741 is HIGH. When the door is closed, the pin-6 of IC 741 is turned Off. When the door is closed back, it triggers the IC 4017 decade counter and hence the relay toggles ON and OFF for each door open and close operation.

6.Circuit Diagram of Continuity Tester:

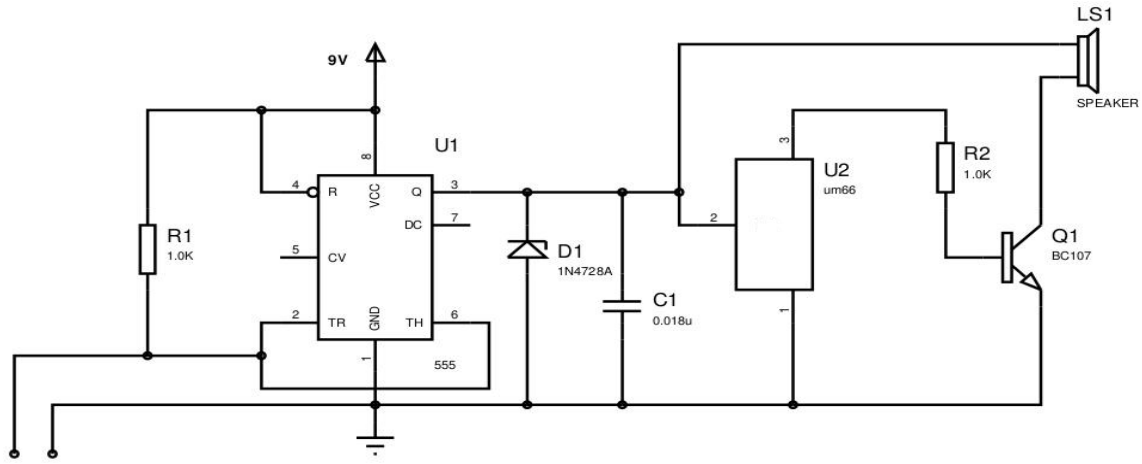

There are many circuit testers already designed but this comes with an improvement that when the circuit detects the connection, it makes a melodious sound which is pleasing to hear instead of the irritating buzzer sound which is intolerable to hear. That too, this circuit does it using integrated circuits wherever possible in an efficient manner so that the hardware is kept to a minimum and the circuit size is also reduced.The circuit uses the 555 IC timer in buffer mode. The output of the 555 IC is a DC voltage when the circuit probes detects the connection shorted. This output is given to a music generating IC which is UM66. This music generating integrating circuit is then given the input from the output of the IC 555. The output is high only when the circuit detects the probes are shorted. If not, the output is kept low. The music which is generated by the integrated circuit um66 can he heard through the loudspeaker. The loudspeaker used is a mini 8 ohms loudspeaker. The circuit can be conveniently assembled onto a printed circuit board so that it comes handy whenever we need to test a circuit for continuity or short circuits. A battery power supply can be used for powering this circuit as the circuit is made to consume very little power due to which using a battery based power supply is ideal as the batteries will last longer maintaining the portability of the circuit.

7. 555 Timer IC Testing Simple Circuit:

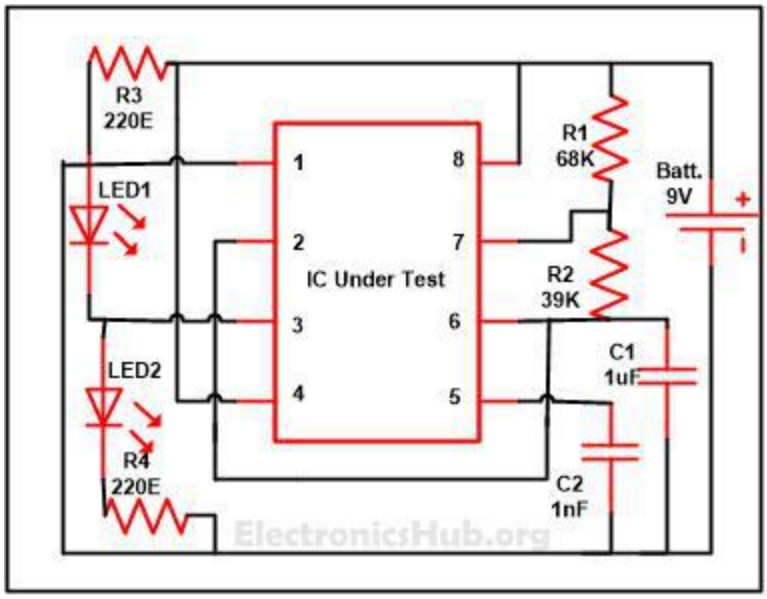

555 Timer IC Testing Circuit

Components used in this Circuit:

- IC-NE555
- R1-68K
- R2-39K
- R3,R4-20E
- C1-1uF/25V
- C2-1nF
- LED1,LED2

This simple 555 IC testing-circuit tests your entire 555 timer IC, so before using your IC check immediately that your IC is good or bad by checking it. This can be done by checking the IC that is it is oscillating or not. Or you can use this circuit in some other circuits also to troubleshoot the proper working of 555 IC.This tester will rapidly tell you if the timer is functional or not. Important feature of this circuit is it will tell 555 timer is shorted or it is not oscillating. Assemble the circuit properly as shown in circuit diagram.

How to Check the 555 Timer IC:

First of all insert the IC in socket very carefully so that no pin of 555 timer get damage. Now to see the result, switch on the power supply. If your 555 timer is working properly, both the LED1 and LED2 will glow. And any of the LEDs is off or both LED1 and LED2 are not glowing means your 555 timer IC is faulty.

Working of 555 Timer IC Circuit:

In this circuit, we have used the NE555 IC as an astable multivibrator and when power is provided to circuit, the LEDs will start blinking which will show that the IC is working. The blinking rate of LEDs can be changed by increasing or decreasing the values of resistor R1 and R2 and capacitor C1.You can calculate the time duration with the help of formula given below:

$$T = 0.7(R1+2R2)*C1 \text{ in seconds.}$$

As soon as power supply is provided, C1 will start charging through R1and R2.When the voltage across C1 rises above 2/ 3 of supply voltage, the internal Flip Flop toggles. As a result, pin 7 becomes low and C1 starts discharging. When the voltage across C1 goes below 1/ 3 of supply voltage, the internal Flip Flop resets and pin 7 goes high. The C1 again starts charging. All this will happen only when your IC is in good condition. According to the frequency as set with the help of resistor R1, R2 and capacitor C1 charging and discharging take place and LED1 and LED2 will flash accordingly. From these observations, we can conclude that IC NE555 is faulty or not.

8.Circuit Diagram of Cell Phone Detector:

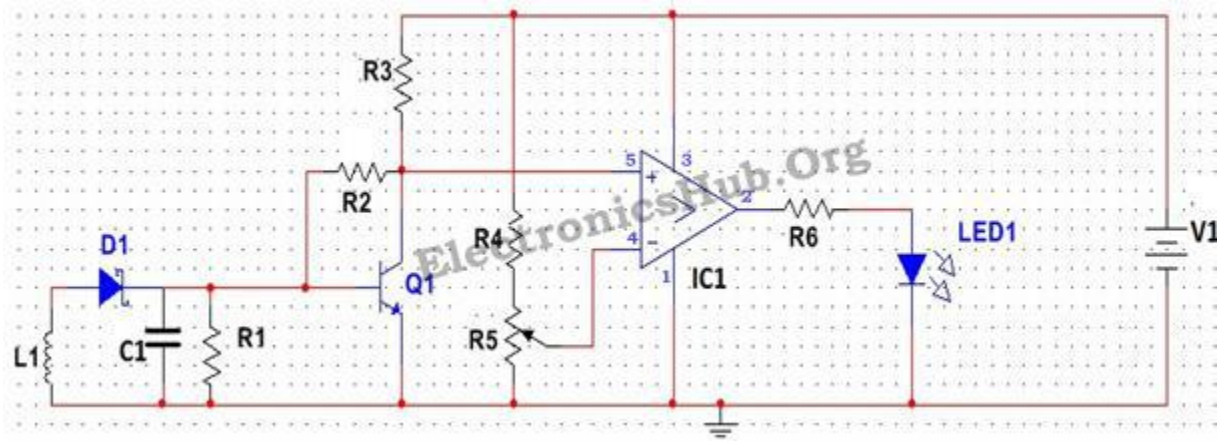

Circuit Diagram of Cell Phone Phone Detector

Circuit Components:

- V1 = 12V
- L1 = 10uH
- R1 = 100Ohms
- C1 = 100nF
- R2 = 100K
- R3 = 3K
- Q1 = BC547
- R4 = 200 Ohms
- R5 = 100 Ohms
- IC1= LM339
- R6 = 10 Ohms
- LED = Blue LED

Cell Phone Detector Circuit Design:

Detector Circuit Design:

The detector circuit consists of an inductor, diode, a capacitor and a resistor. Here an inductor value of 10uH is chosen. A Schottky diode BAT54 is chosen as the detector diode, which can

rectify low frequency AC signal. The filter capacitor chosen in a 100nF ceramic capacitor, used to filter out AC ripples. A load resistor of 100 Ohms is used.

Amplifier Circuit Design:

Here a simple BJT BC547 is used in common emitter mode. Since the output signal is of low value, the emitter resistor is not required in this case. The collector resistor value is determined by the value of battery voltage, collector emitter voltage and collector current. Now the battery voltage is chosen to be 12 V (since maximum open source collector emitter voltage for BC 547 is 45V), operating point collector emitter voltage is 5 V and collector current is 2 mA. This gives a collector resistor of approx 3 K. Thus a 3 K resistor is used as Rc. The input resistor is used to provide bias to the transistor and should be of larger value, so as to prevent the flow of maximum current. Here we chose a resistor value of 100 K.

Comparator circuit Design:

Here LM339 is used as comparator. The reference voltage is set at the inverting terminal using a potential divider arrangement. Since output voltage from the amplifier is quite low, the reference voltage is set low of the order of 4V. This is achieved by selecting a resistor of 200 Ohms and a potentiometer of 330 Ohms. An output resistor of value 10 Ohms is used as a current limiting resistor.

Mobile Phone Tracking Circuit Operation:

In normal condition, when there is no RF signal, the voltage across the diode will be negligible. Even though this voltage is amplified by the transistor amplifier, yet the output voltage is less than the reference voltage, which is applied to the inverting terminal of the comparator. Since the voltage at non inverting terminal of the OPAMP is less than the voltage at the inverting terminal, the output of the OPAMP is low logic signal.Now when a mobile phone is present near the signal, a voltage is induced in the choke and the signal is demodulated by the diode. This input voltage is amplified by the common emitter transistor. The output voltage is such that it is more than the reference output voltage. The output of the OPAMP is thus a logic high signal and the LED starts

glowing, to indicate the presence of a mobile phone. The circuit has to be placed centimeters away from the object to be detected.

9.

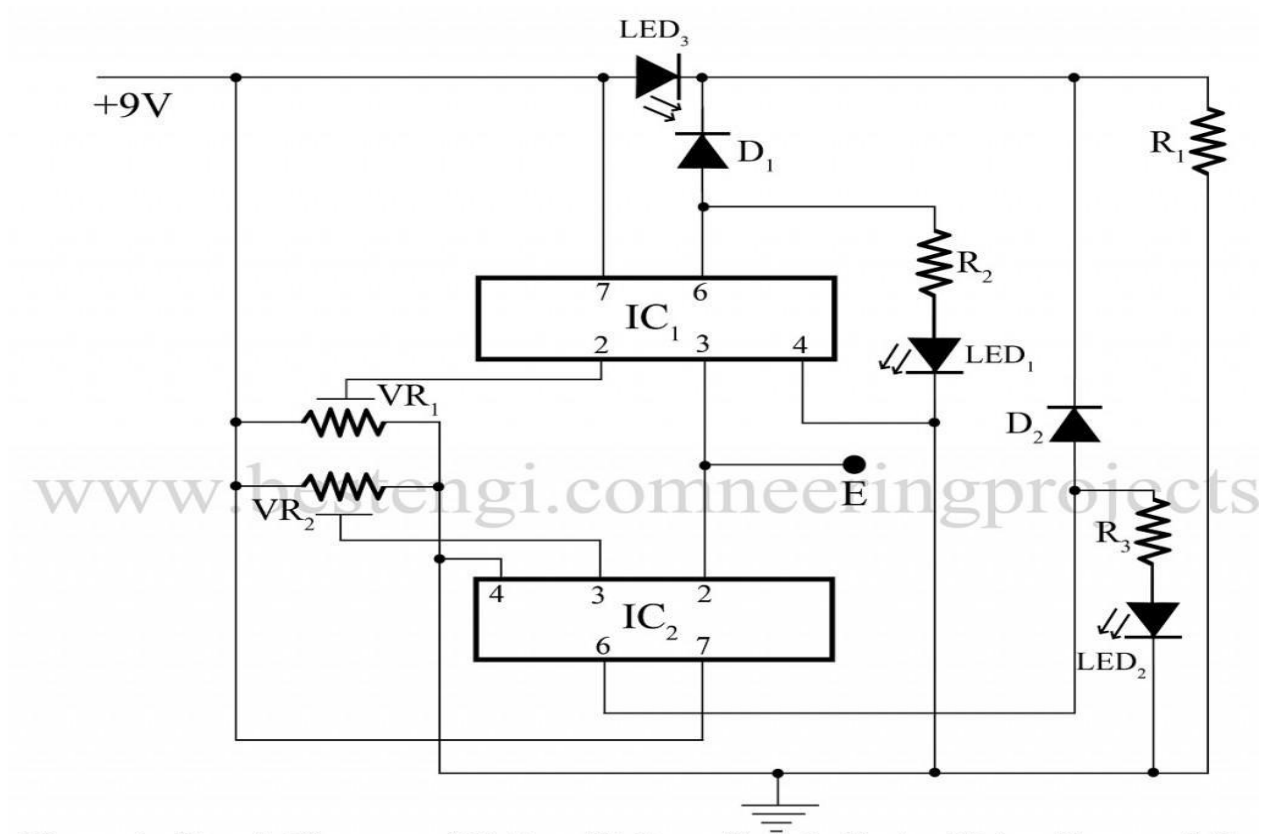

Battery Voltage State Indicator using 741

Here is a simple circuit using op-amp 741 called "Battery voltage state indicator" used to indicate whether the battery is charged or not. The circuit shows three state of battery voltage i.e. charged, discharged and normal using three different color LEDs (LED_1, LED_2 and LED_3).

Circuit Description of Battery Voltage State Indicator: The circuit of battery voltage state indicator is build around very popular and low costs op-amp IC 741. This circuit uses two op-amps in comparator mode, which compare the battery voltage with references voltage. The battery voltage is connected to E (pin 2 of IC_1 and pin 3 of IC_2) as show in circuit diagram, which further compares with reference voltage E_1 and E_2.

www.btechengi.comneeringprojects

Figure 1: Circuit Diagram of Battery Voltage State Indicator Using Op amp 741

If the battery voltage is less then 11V, LED_2 glow, similarly if battery voltage is 11V to 13V LED_3 glow and if the battery voltage is greater than 13V LED_1 glow.

The variable resistors VR_1 and VR_2 is so adjusted that the voltage between pin 2 of IC_1 and

earth is 13V and voltage between pin 3 of IC_3 and earth I 11V.

Resistor (all ¼-watt, ± 5% Carbon)

$R_1 – R_3$ = 2.7 KΩ, VR_1, VR_2 = 22 KΩ

Semiconductors

IC_1, IC_3 = 741, D_1, D_2 = 1N4148, LED_1 = Red LED, LED_2 = Orange LED, LED_3 = Green LED